CENÁRIO

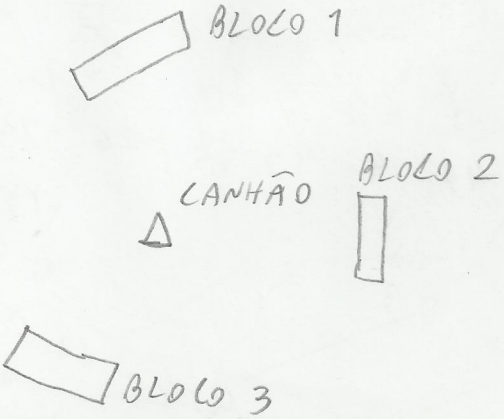

EXEMPLOS BLOCOS

2 + 5

6	8
5	7

JOGADOR DEVE ALERTAR O 7

1 + 2 + 3

4	3
5	6

DEVE ALERTAR O 6

2 + 3

4	1
3	0

DEVE ALERTAR O 4 E 1.