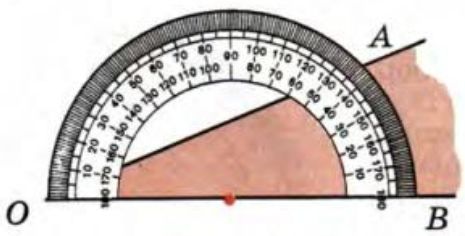

Рис. 5

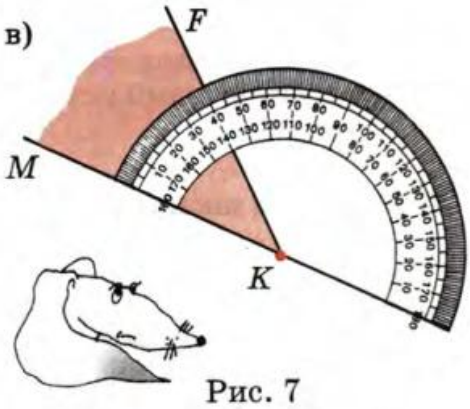

Рис. 7

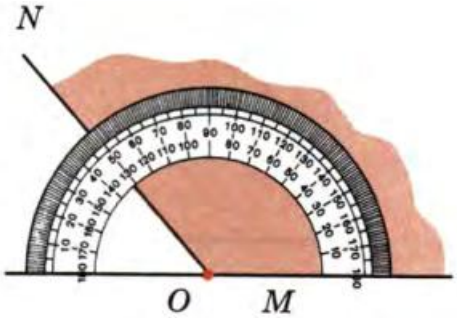

1) How many degrees these angles?
2) What type of angle are these?
3) In which picture is the protractor placed incorrectly?

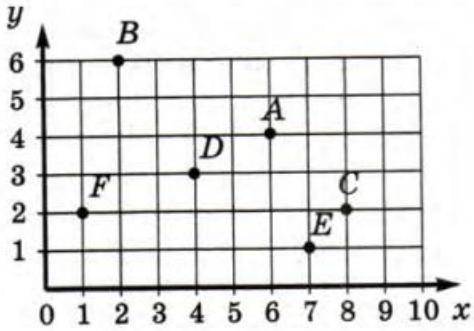

What are he coordinates of points ?

1

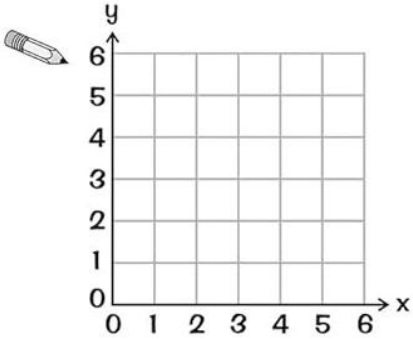

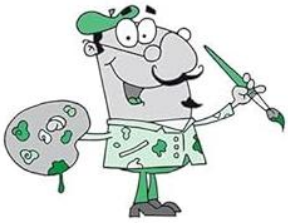

A polygon has vertices at (1,1), (2,4), (4,4), (5,3) and (4,1).

Use this information to draw the shape on the grid.

2 marks

quater = 15 minutes = четверть

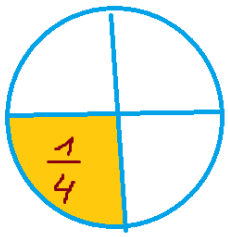

half = 30 minutes = половина

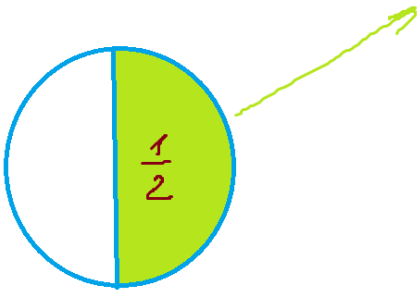

Draw hands on the clock to show the correct time.

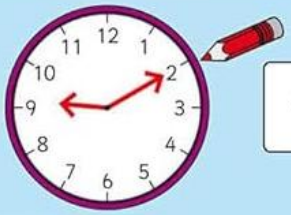

ten past nine

1 half past seven

2 quarter past ten

3 quarter to five

6 half past eleven

7 half past one

8 quarter to twelve