Tommy Drawl // Tue/Thu (4:00 p.m. - 5:10 p.m.) // CS303 Assignment 4 Tree Solutions

Q1)

a)

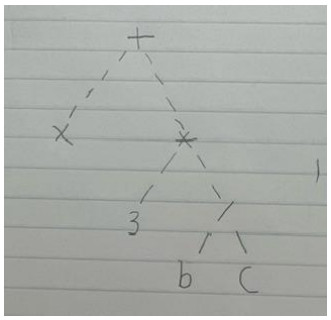

Inorder Traversal: x / y + 3 * b / c

b)

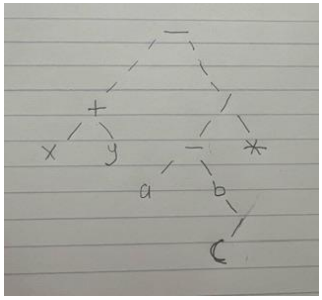

Postorder traversal: x y z + a b – c * / –

c)

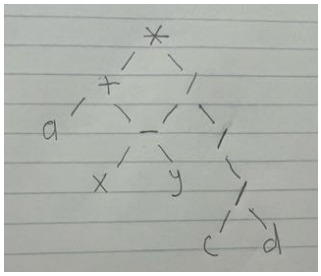

Preorder traversal: * + a – x y / c d

Q2)

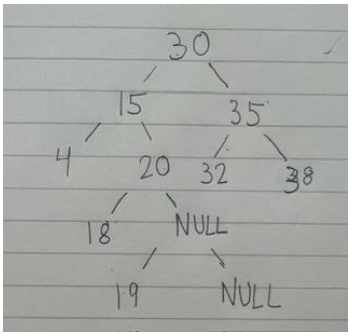