16-385 Computer Vision, Spring 2020

# Homework Assignment 1
# Image Filtering and Hough Transform

Due Date: Wed February 5, 2020 23:59

In this assignment you will be implementing some basic image processing algorithms and putting them together to build a Hough Transform based line detector. Your code will be able to find the start and end points of straight line segments in images. We have included a number of images for you to test your line detector code on. Like most vision algorithms, the Hough Transform uses a number of parameters whose optimal values are (unfortunately) data dependent, that is, a set of parameter values that works really well on one image might not be best for another image. By running your code on the test images you will learn about what these parameters do and how changing their values effects performance.

Many of the algorithms you will be implementing as part of this assignment are functions in the Matlab image processing toolbox. You are not allowed to use calls to functions in this assignment. You may however compare your output to the output generated by the image processing toolboxes to make sure you are on the right track.

## Instructions

1. **Integrity and collaboration:** Students are encouraged to work in groups but each student must submit their own work. If you work as a group, include the names of your collaborators in your write up. Code should **NOT** be shared or copied. Please **DO NOT** use external code unless permitted. Plagiarism is strongly prohibited and may lead to failure of this course.

2. **Start early!** Especially those not familiar with Matlab.

3. **Questions:** If you have any questions, please look at Piazza first. Other students may have encountered the same problem, and it may be solved already. If not, post your question on the discussion board. Teaching staff will respond as soon as possible.

4. **Write-up:** Your write-up should mainly consist of three parts, your answers to theory questions, the resulting images of each step, that is, the output of `houghScript.m`, and the discussions for experiments. Please note that we **DO NOT** accept handwritten scans for your write-up in this assignment. Please type your answers to theory questions and discussions for experiments electronically.

5. **Submission:** Your submission for this assignment should be a zip file, `<andrew-id.zip>`, composed of your write-up, your Matlab implementations (including any helper functions), and your implementations, results for extra credit (optional). Please make sure

to remove the `data/` and `result/` folders, the `houghScript.m` and `drawLine.m` scripts, and any other temporary files you generated.

Your final upload should have the files arranged in this layout:

`<AndrewID>.zip`

- `<AndrewId>`
  - `<AndrewId>.pdf`
  - `matlab`
    - `myImageFilter.m`
    - `myEdgeFilter.m`
    - `myHoughTransform.m`
    - `myHoughLines.m`
    - any helper functions you need
  - `ec`
    - `myHoughLineSegments.m`
    - `ec.m`
    - your own images
    - your own results

6. **File paths:** Please make sure that any file paths that you use are relative and not absolute. Not `imread('/name/Documents/subdirectory/hw1/data/xyz.jpg')` but `imread('../data/xyz.jpg')`.

# 1 Theory questions

**Type down your answers for the following questions in your write-up.** Each question should only take a couple of lines. In particular, the "proofs" do not require any lengthy calculations. If you are lost in many lines of complicated algebra you are doing something much too complicated (or wrong).

### Q1.1 Hough Transform Line Parametrization (20 points)

1. Show that if you use the line equation $\rho = x\cos\theta + y\sin\theta$, each image point $(x, y)$ results in a sinusoid in $(\rho, \theta)$ Hough space. Relate the amplitude and phase of the sinusoid to the point $(x, y)$.
2. Why do we parametrize the line in terms $(\rho, \theta)$ instead of the slope and intercept $(m, c)$? Express the slope and intercept in terms of $(\rho, \theta)$.
3. Assuming that the image points $(x, y)$ are in an image of width $W$ and height $H$, that is, $x \in [1, W]$, $y \in [1, H]$, what is the maximum absolute value of $\rho$, and what is the range for $\theta$?

4. For point $(10, 10)$ and points $(20, 20)$ and $(30, 30)$ in the image, plot the corresponding sinusoid waves in Hough space, and visualize how their intersection point defines the line. What is $(m, c)$ for this line? Please use Matlab to plot the curves and report the result in your write-up.

# 2 Implementation

We have included a main script named houghScript.m that takes care of reading in images from a directory, making function calls to the various steps of the Hough transform (the functions that you will be implementing) and generates images showing the output and some of the intermediate steps. You are free to modify the script as you want, but note that TAs will run the original houghScript.m while grading. Please make sure your code runs correctly with the original script and generates the required output images.

**Every script and function you write in this section should be included in the `matlab/` directory. Please include resulting images in your write-up.**

### Q2.1 Convolution (20 points)

Write a function that convolves an image with a given convolution filter

```
function [img1] = myImageFilter(img0, h)
```

As input, the function takes a greyscale image (`img0`) and a convolution filter stored in matrix `h`. The output of the function should be an image `img1` of the same size as `img0` which results from convolving `img0` with `h`. You can assume that the filter `h` is odd sized along both dimensions. You will need to handle boundary cases on the edges of the image. For example, when you place a convolution mask on the top left corner of the image, most of the filter mask will lie outside the image. One solution is to output a zero value at all these locations, the better thing to do is to pad the image such that pixels lying outside the image boundary have the same intensity value as the nearest pixel that lies inside the image.

You can call Matlab's function to pad array. However, your code can not call on Matlab's `imfilter`, `conv2`, `convn`, `filter2` functions, or any other similar functions. You may compare your output to these functions for comparison and debugging. This function should be vectorized. Examples and meaning of vectorization can be found here. Specifically, try to reduce the number of `for` loops that you use in the function as much as possible.

### Q2.2

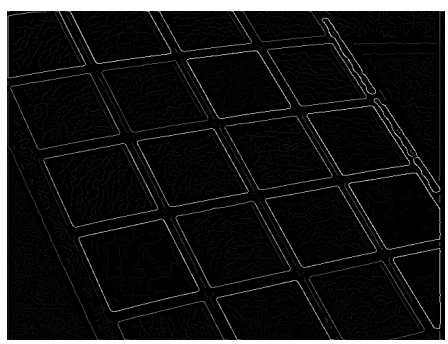

Figure 1: Edge detection result.

Edge detection (20 points)

Write a function that finds edge intensity and orientation in an image. Display the output of your function for one of the given images in the handout.

```
function [img1] = myEdgeFilter(img0, sigma)
```

The function will input a greyscale image (`img0`) and scalar (`sigma`). `sigma` is the standard deviation of the Gaussian smoothing kernel to be used before edge detection. The function will output `img1`, the edge *magnitude* image.

First, use your convolution function to smooth out the image with the specified Gaussian kernel. This helps reduce noise and spurious fine edges in the image. Use `fspecial` to get the kernel for the Gaussian filter. The size of the Gaussian filter should depend on `sigma` (e.g., `hsize = 2 * ceil(3 * sigma) + 1`).

The edge magnitude image `img1` can be calculated from image gradients in the $x$ direction and $y$ direction. To find the image gradient `imgx` in the $x$ direction, convolve the smoothed image with the $x$-oriented Sobel filter. Similarly, find image gradient `imgy` in the $y$ direction by convolving the smoothed image with the $y$-oriented Sobel filter. You can also output `imgx` and `imgy` if needed.

In many cases, the high gradient magnitude region along an edge will be quite thick. For finding lines its best to have edges that are a single pixel wide. Towards this end, make your edge filter implement non-maximum suppression, that is for each pixel look at the two neighboring pixels along the gradient direction and if either of those pixels has a larger gradient magnitude then set the edge magnitude at the center pixel to zero. Map the gradient angle to the closest of 4 cases, where the line is sloped at almost 0°, 45°, 90°, and 135°. For example, 30° would map to 45°. The gradient angle can be computed by taking the inverse tangent of the ratio of the gradient magnitude in the $y$ direction to the gradient magnitude in the $x$ direction.

For more details about non-maximum suppression, please refer to the last page of this handout.

Your code cannot call on Matlab's `edge` function, or any other similar functions. You may use `edge` for comparison and debugging. A sample result is shown in Figure 1.

### Q2.3

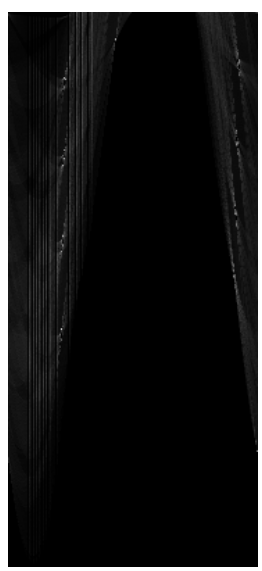

Figure 2: Hough transform result.

The Hough transform (20 points)

Write a function that applies the Hough Transform to an edge magnitude image. Display the output for one of the images in the write-up.

```
function [H, rhoScale, thetaScale] = myHoughTransform(Im, threshold,
                                                        rhoRes,thetaRes)
```

`Im` is the edge magnitude image, `threshold` (scalar) is a edge strength threshold used to ignore pixels with a low edge filter response. `rhoRes` (scalar) and `thetaRes` (scalar) are the resolution of the Hough transform accumulator along the $\rho$ and $\theta$ axes respectively. `H` is the Hough transform accumulator that contains the number of "votes" for all the possible lines passing through the image. `rhoScale` and `thetaScale` are the arrays of $\rho$ and $\theta$ values over which `myHoughTransform` generates the Hough transform matrix `H`. For example, if `rhoScale(i)` $= \rho_i$ and `thetaScale(j)` $= \theta_i$, then `H(i,j)` contains the votes for $\rho = \rho_i$ and $\theta = \theta_i$.

First, threshold the edge image. Each pixel $(x, y)$ above the threshold is a possible point on a line and votes in the Hough transform for all the lines it could be a part of. Parametrize lines in terms of $\theta$ and $\rho$ such that $\rho = x \cos\theta + y \sin\theta$, $\theta \in [0, 2\pi]$ and $\rho \in [0, M]$. $M$ should be large enough to accommodate all lines that could lie in an image. Each line in the image corresponds to a unique pair $(\rho, \theta)$ in this range. Therefore, $\theta$ values corresponding to negative $\rho$ values are invalid, and you should not count those votes.

The accumulator resolution needs to be selected carefully. If the resolution is set too low, the estimated line parameters might be inaccurate. If resolution is too high, run time will increase and votes for one line might get split into multiple cells in the array.

Your code cannot call Matlab's `hough` function, or any other similar functions. You may use `hough` for comparison and debugging. A sample visualization of `H` is shown in Figure 2.

**Q2.4 Finding lines** (15 points)

Write a function that uses the Hough transform output to detect lines,

```
function [rhos, thetas] = myHoughLines(H, nLines)
```

where `H` is the Hough transform accumulator, and `nLines` is the number of lines to return. Outputs `rhos` and `thetas` are both `nLines`$\times 1$ vectors that contain the row and column coordinates of peaks in `H`, that is, the lines found in the image.

Ideally, you would want this function to return the $\rho$ and $\theta$ coordinates for the `nLines` highest scoring cells in the Hough accumulator. But for every cell in the accumulator corresponding to a real line (likely to be a locally maximal value), there will probably be a number of cells in the neighborhood that also scored high but should not be selected. These non maximal neighbors can be removed using non maximal suppression. Note that this non maximal suppression step is different from the one performed earlier. Here you will consider all neighbors of a pixel, not just the pixels lying along the gradient direction. You can either implement your own non maximal suppression code or find a suitable function on the Internet (you must acknowledge and cite the source in your write- up, as well as hand in the source in your `matlab/` directory). Another option is to use Matlab function `imdilate`.

Once you have suppressed the non maximal cells in the Hough accumulator, return the coordinates corresponding to the strongest peaks in the accumulator.

Your code can not call on Matlab's `houghpeaks` function or other similar functions. You may use `houghpeaks` for comparison and debugging.

**Q2.5**

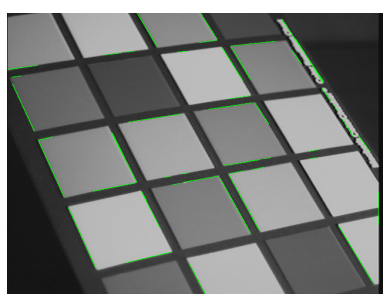

Figure 3: Line segment result.

**Fitting line segments for visualization** (5 points)

Now you have the parameters $\rho$ and $\theta$ for each line in an image. However, this is not enough for visualization. We still need to prune the detected lines into line segments that do not extend beyond the objects they belong to. This is done by `houghlines` and `drawLines.m`. See the script `houghScript.m` for more details. You can modify the parameters of `houghlines` and see how the visualizations change. As shown in Figure 3, the result is not perfect, so do not worry if the performance of your implementation is not good. You can still get full credit as long as your implementation makes sense.

**Q2.5x Implement *houghlines* yourself** (extra: 10 points)

In Q2.5, we used the Matlab built-in function `houghlines` to prune the detected lines into line segments that do not extend beyond the objects they belong to. Now, it's our turn to implement one ourselves! Please write a function named `myHoughLineSegments` and then compare your results with the Matlab built-in function in your write-up. Show at least one image for each and briefly describe the differences.

```
function [lines] = myHoughLineSegments(lineRho, lineTheta, Im)
```

Your function should output `lines` as a Matlab array of structures containing the pixel locations of the start and end points of each line segment in the image. The start location of the $i^{th}$ line segment should be stored as a $2 \times 1$ vector `lines(i).start` and the end location as a $2 \times 1$ vector in `lines(i).stop`. Remember to save your implementation in the `ec/` directory.

Your code can not call on Matlab's `houghlines` function, or any other similar functions. You may use `houghlines` for comparison and debugging.

# 3 Experiments

**Q3.1** (15 points)

Use the script included to run your Hough detector on the image set and generate intermediate output images. Include the set of intermediate outputs for one image in your write-up. Did your code work well on all the image with a single set of parameters? How did the optimal set of parameters vary with images? Which step of the algorithm causes the most problems? Did you find any changes you could make to your code or algorithm that improved performance? In your write-up, you should describe how well your code worked on different images, what effect do the parameters have and any improvements you made to your code to make it work better.

# 4 Try your own images!

**Q4.1x Implement *houghlines* yourself** (extra: 10 points)

Take five pictures, either with a camera of your own, or from the Internet. Write a script `ec.m` to take care of reading in your images (use a relative path here, not absolute), making function calls to the various steps of the Hough transform, and generating images showing the output and some of the intermediate steps (like `houghScript.m`). Submit your own images and `ec.m` in `ec/`. Please include resulting images in your write-up.

# 5 Non-maximum suppression

Non-maximum suppression (NMS) is an algorithm used to find local maxima using the property that the value of a local maximum is greater than its neighbors. To implement the

NMS in 2D image, you can move a $3 \times 3$ (or $7 \times 7$, etc.) filter over the image. At every pixel, the filter suppresses the value of the center pixel (by setting its value to 0) if its value is not greater than the value of the neighbors (in the original image). If you find that your lines are very fat, this method can be used to thin out the line. However, note that it does not take into account the direction of the gradient.

To use NMS for edge thinning which preserves lines, you should compare the gradient magnitude of the center pixel with the neighbors along the gradient direction instead of all the neighbors. Remember that the gradient is perpendicular to the line in the image (that was the definition of an image gradient). To simplify the implementation, you can quantize the gradient direction into one of 0°, 45°, 90° , and 135°, and compare the center pixel with two of the 8 neighbors in the 3  3 window, according to the gradient direction. The value of a center pixel is set to 0 if its gradient magnitude is less than either one or both of its neighbors' values, along the gradient direction.

For example, if the gradient direction of a pixel is 45° (i.e., the image edge is oriented at 135°), we compare its gradient magnitude with the north-east and south-west neighbors and suppress its magnitude if it's not greater than these two neighbors. When the gradient direction at a pixel is 90°, we compare the pixel to its north and south neighbors and suppress its magnitude if it's not greater than these two neighbors. The same logic applies for a gradient direction of 0° and 135°.

In implementing NMS, you will likely find helpful the Matlab function `imdilate`.