KEMAHIRAN KV+KV

Hari: _____ Tarikh: _____

Tuliskan suku kata berdasarkan gambar.

wi	pa	ti	mu	su	ju

1. 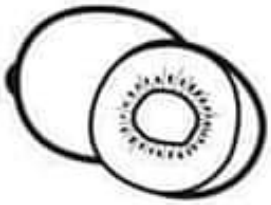

ki	wi

2. 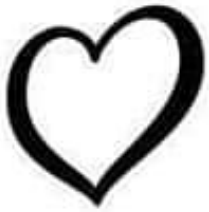

ha	ti

3. 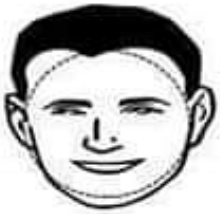

my	ka

4. 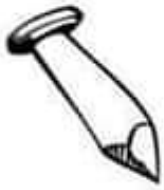

pa	ku

5. 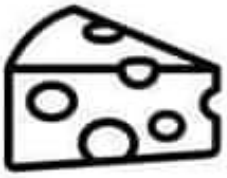

ke	ju

6. 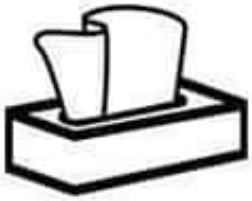

ti	su

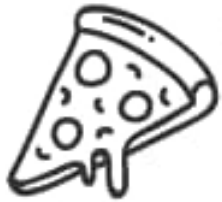

OPERASI TOLAK

Arahan : Selesaikan. Guna gambar sebagai bantuan

10 - 9 = 1	10 - 4 = 6	10 - 6 = 4
10 - 8 = 2	10 - 3 = 7	10 - 5 = 5
10 - 7 = 3	10 - 2 = 8	10 - 2 = 8
10 - 6 = 4	10 - 1 = 9	10 - 8 = 2
10 - 5 = 5	10 - 0 = 10	10 - 1 = 9

KITPRAMENULIS.COM

Name : _____ Date : _____

Write the correct words.

~~chair~~	~~cup~~	axe	~~cat~~	~~bird~~	~~ball~~	~~book~~
~~apple~~	~~ant~~	~~cap~~	~~cake~~	~~bag~~	~~bee~~	~~cow~~

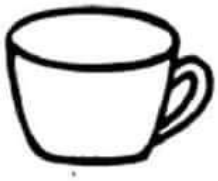

cup

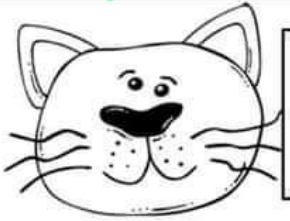

cat

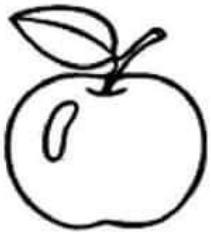

apple

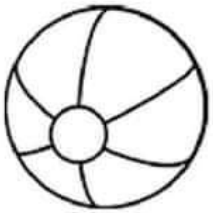

ball

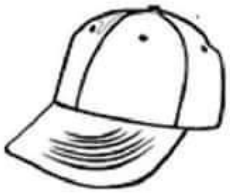

cap

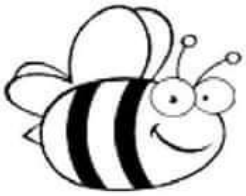

bee

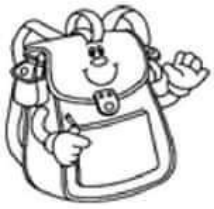

bag

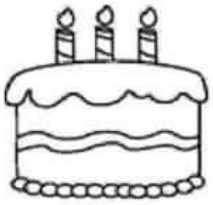

cake

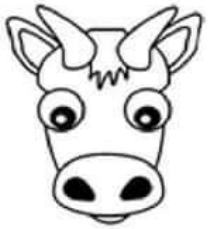

cow

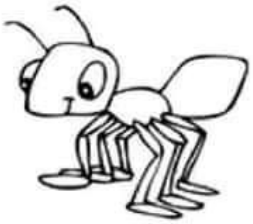

ant

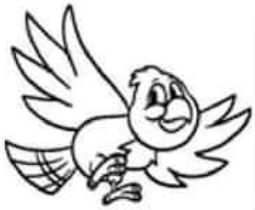

bird

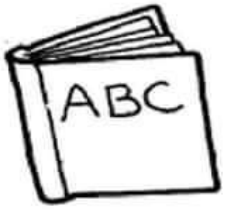

book

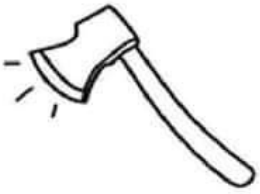

axe

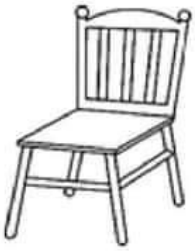

chair

Name : _____

Sequence Writing
for Beginning Writers

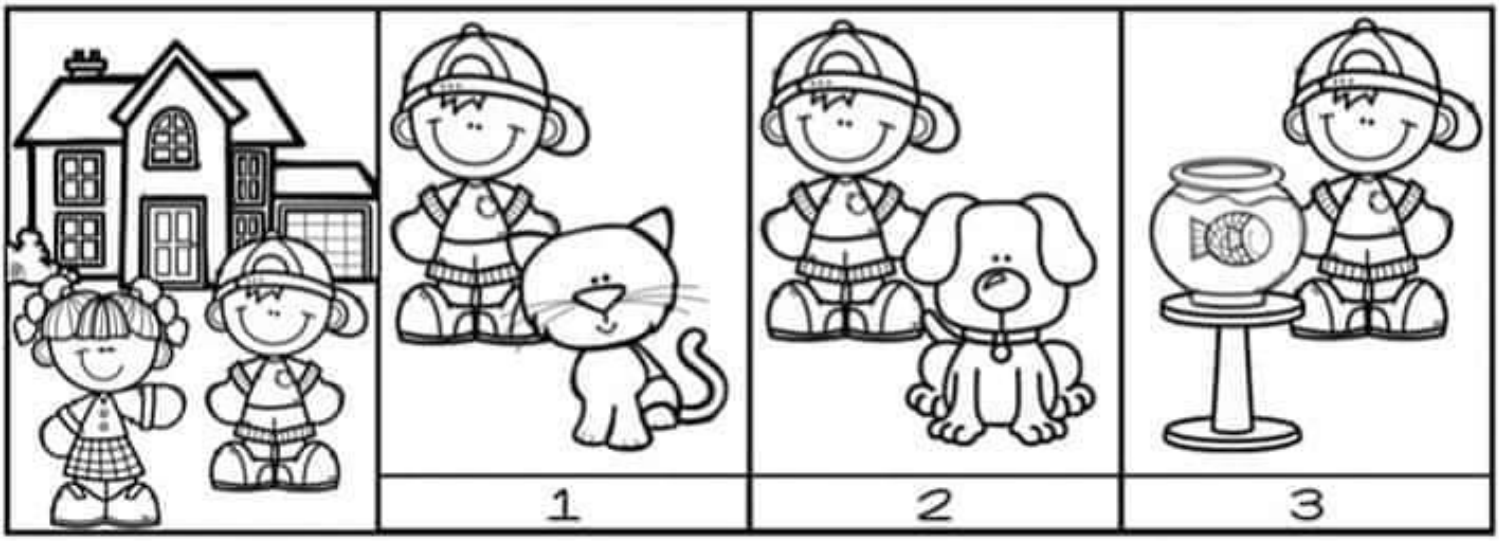

Observe the pictures in order and finish the sentences.

I went to my friend's house.

First, I saw his cat

Then, I saw his dog

Last, I saw his fish

He loves his pet.

©MissFaleena

Pilih suku kata yang sesuai dan salin semula.

ca	ban	
	wan	✓
	man	

cawan

ge	lom	
	lis	
	lap	✓

gelap

ke	bun	✓
	ban	
	ber	

kebun

ba	tan	
	dan	✓
	lan	

badan

ti	bul	
	dur	✓
	rak	

tidur

ka	pin	
	tas	
	tak	✓

katak

ru	bis	
	waw	
	mah	✓

rumah

pa	tam	
	gar	✓
	man	

pagar

TcerNabila Collection

Name _____

Two-Digit Addition
Without regrouping

A Tall Order

Add.
Color the spot with the matching sum.

A. 21 + 34 = 55

B. 43 + 40 = 83

C. 60 + 25 = 85

D. 56 + 12 = 68

E. 11 + 13 = 24

F. 32 + 43 = 75

G. 24 + 13 = 37

H. 50 + 47 = 97

I. 42 + 31 = 73

J. 20 + 33 = 53

K. 16 + 20 = 36

L. 37 + 12 = 49

M. 10 + 18 = 28

N. 31 + 53 = 84

O. 29 + 70 = 99

P. 67 + 11 = 78

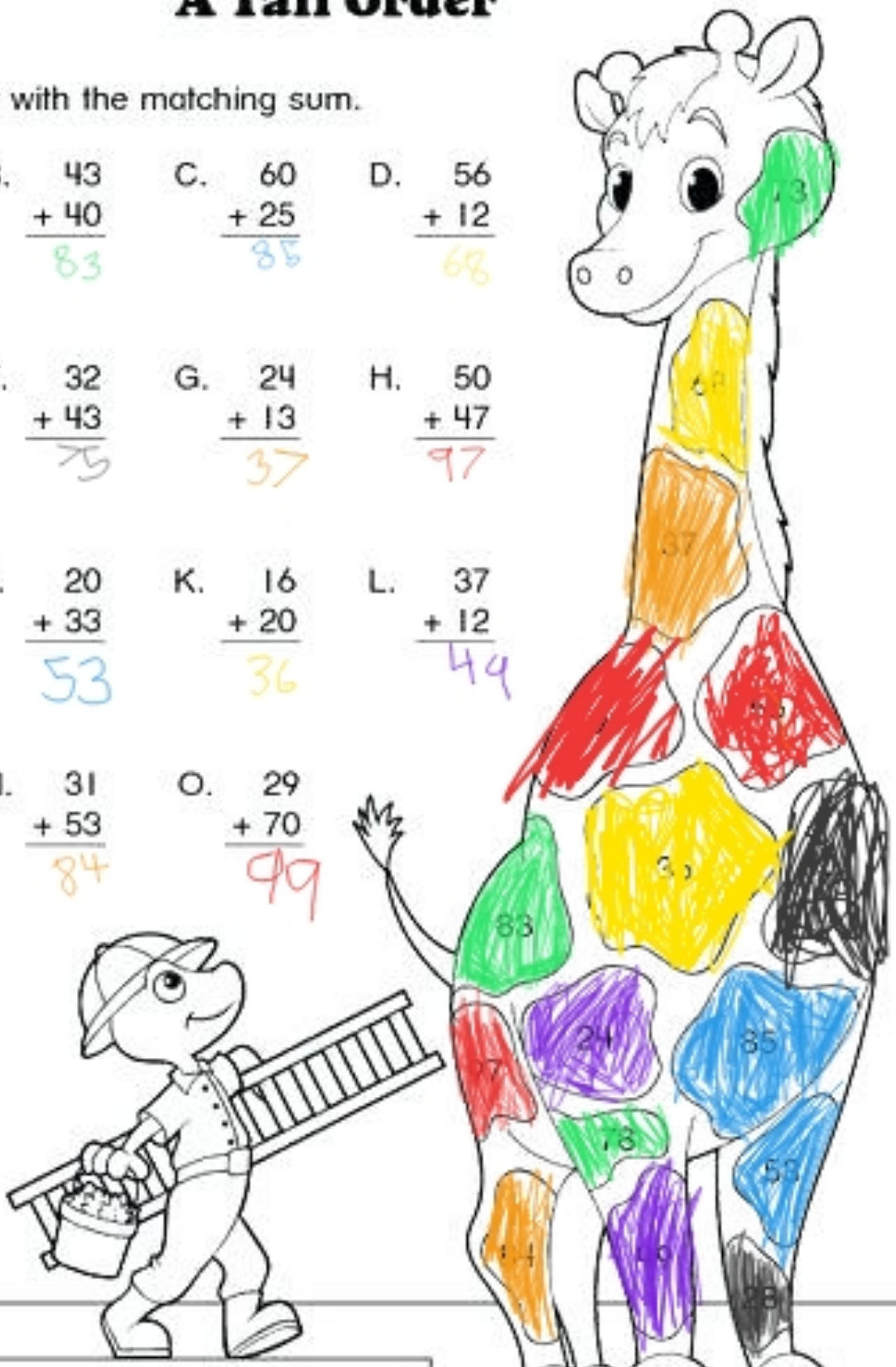

Bonus: Write and solve each problem. Add the sum of E to the sum of F. Add the sum of J to the sum of K.

©The Mailbox® • Teacher's Helper® • TEC40054 • April/May 2011

Name _____

Addition Practice

Worksheet 2

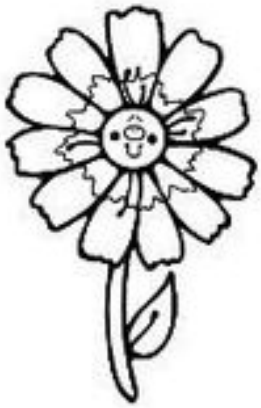

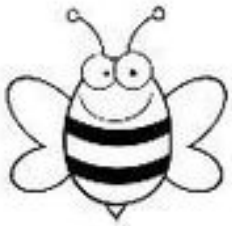

Add.

0 + 1 = 1	5 + 0 = 5	3 + 1 = 4	2 + 0 =	
3 + 0 =	1 + 2 = 3	2 + 2 = 4	4 + 1 = 5	0 + 5 =
1 + 4 = 5	3 + 2 = 5	2 + 1 = 3	4 + 0 = 4	5 + 0 = 5
0 + 0 = 0	1 + 1 = 2	2 + 2 = 4	3 + 0 = 3	4 + 1 = 5
1 + 3 = 4	0 + 3 = 3	2 + 0 = 2	3 + 1 = 4	

Name : _____

Choose the correct answer.

watch	shorts
skirt	pyjama
cap	blouse

1.

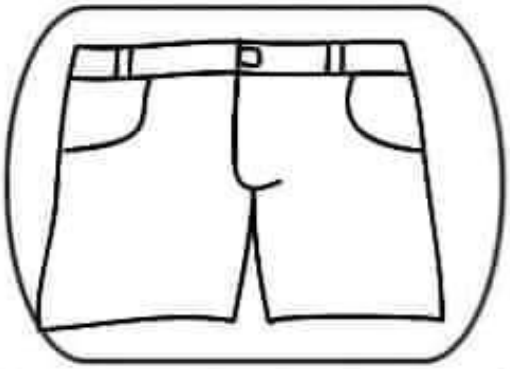

shorts

2.

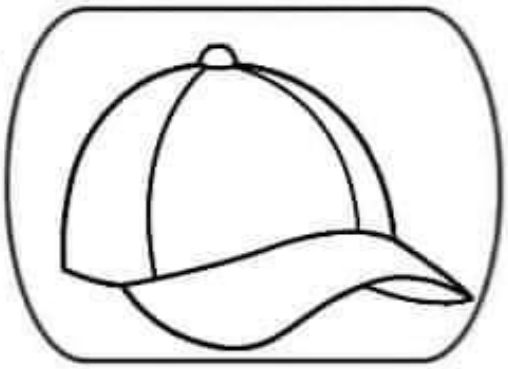

cap

3.

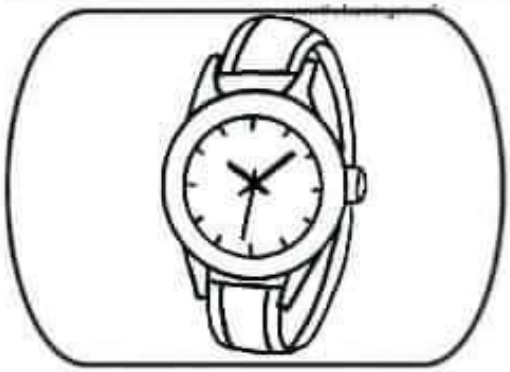

Wach

4.

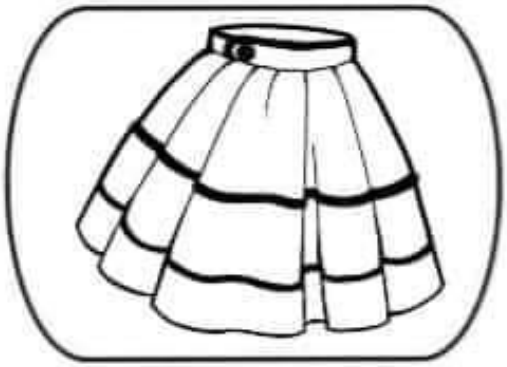

skirt

5.

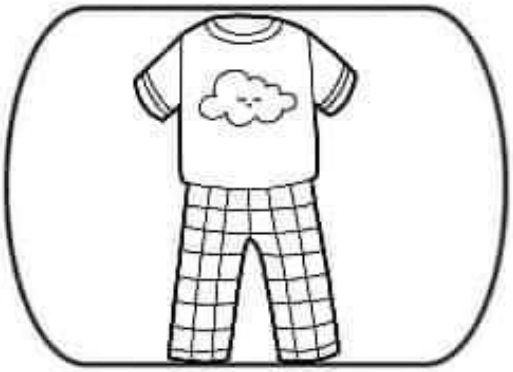

pyjama

6.

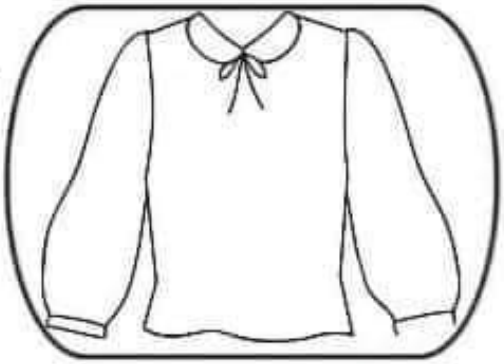

blouse

tc izah

Hari: _____ Tarikh: _____

Tuliskan perkataan berdasarkan gambar.

roti	batu	susu	bahu	tebu	meja	kuku

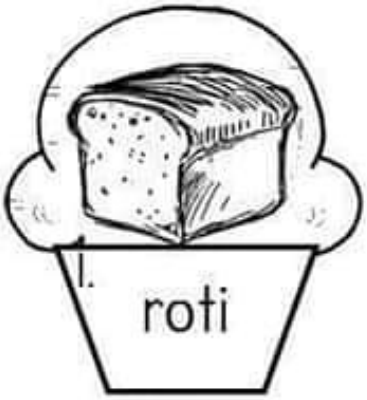

1. roti

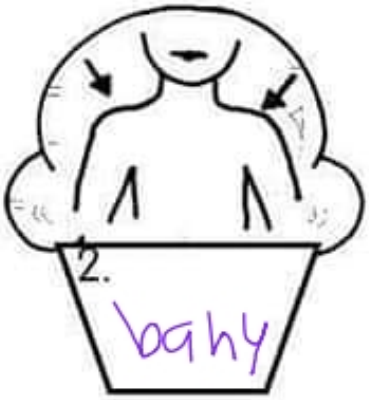

2. bahu

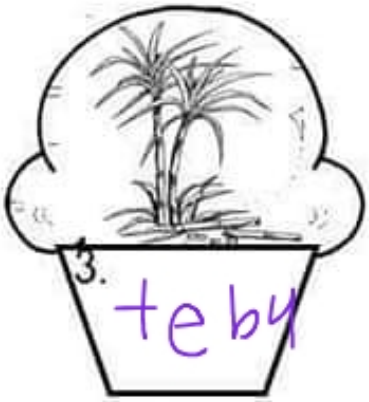

3. tebu

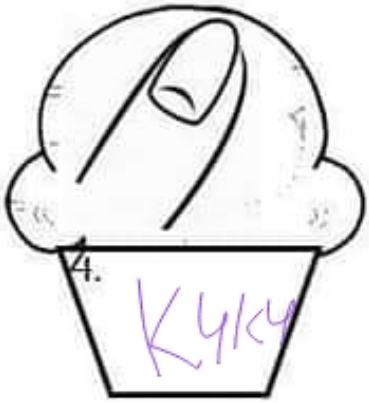

4. kuku

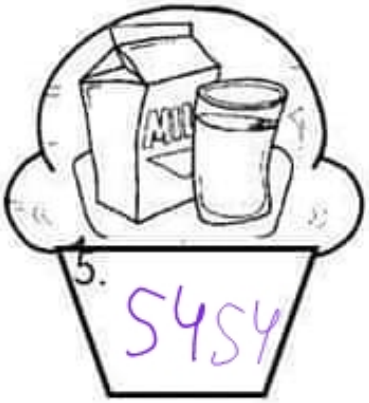

5. susu

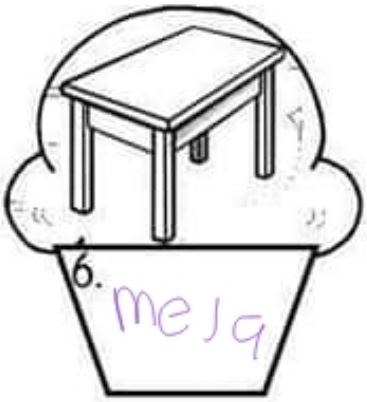

6.

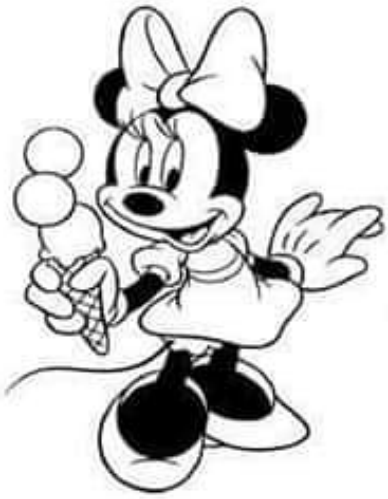

meja

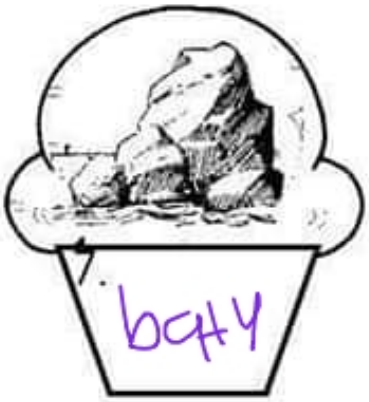

7. batu