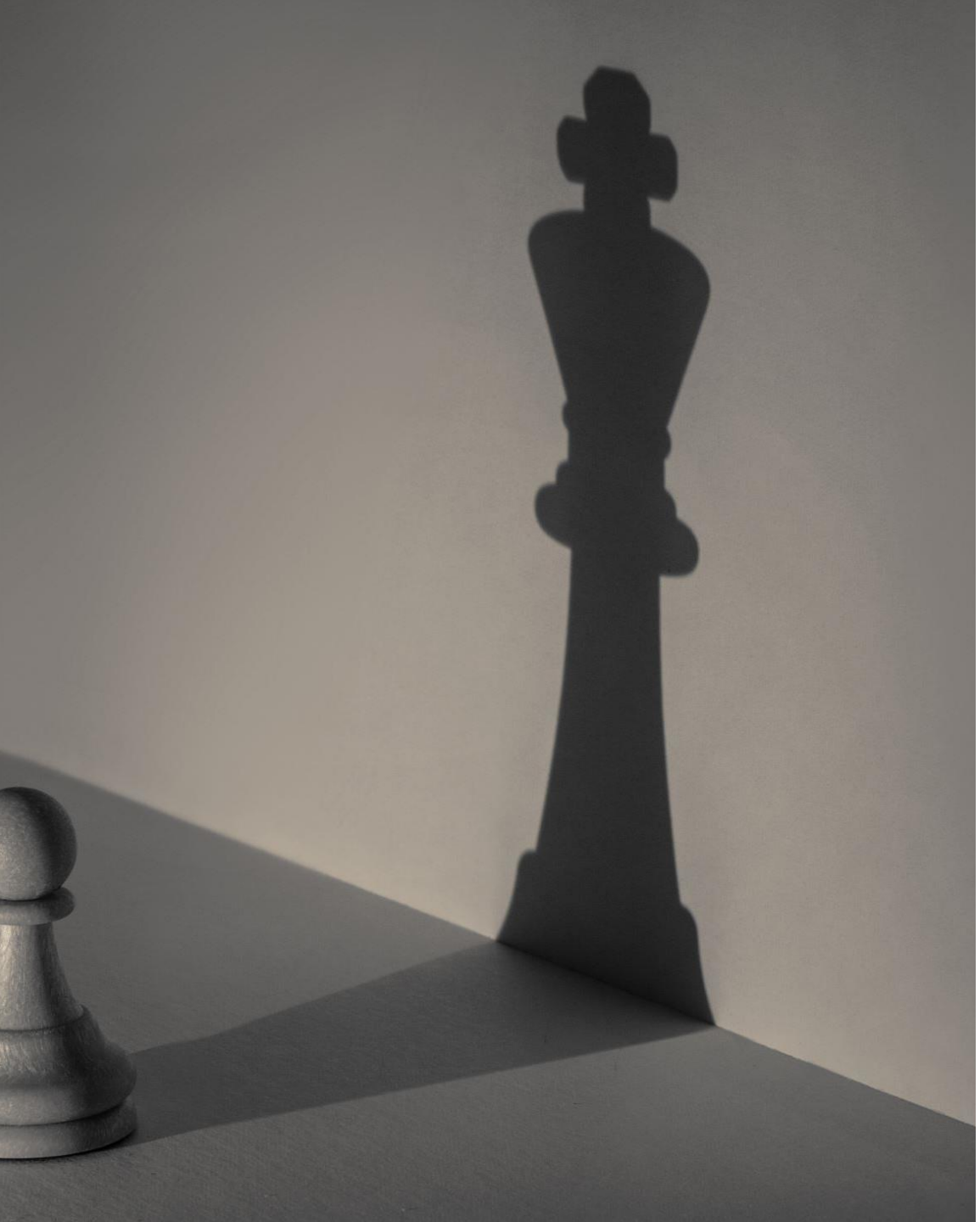

Rook endgames – similar positions

The task in the following pages is as follows.

Select a position that is the most similar to the one in the given example.

For each example, please write down:

- example number
- your choice (A, B, or C)

Which position is the most similar to the one in the given example: A, B, or C?

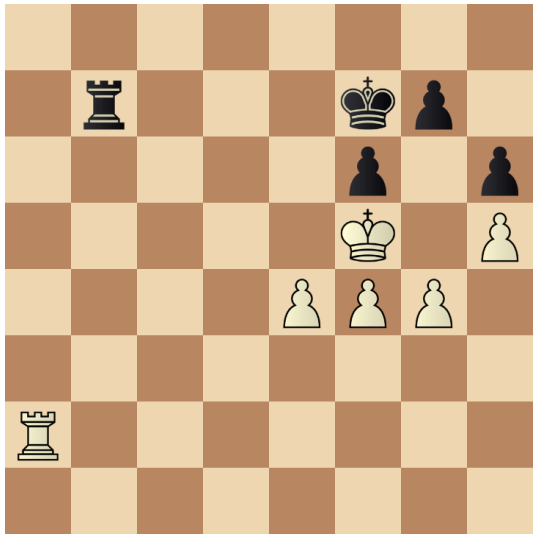

Example 1

25... f6 26. Rb7 Rfb8 27. Rb6 Kf7
28. b3 Rxb6 29. axb6

A

22... Rfe8 23. Rxe8+ Rxe8
24. Kf1 Rb8 25. b3

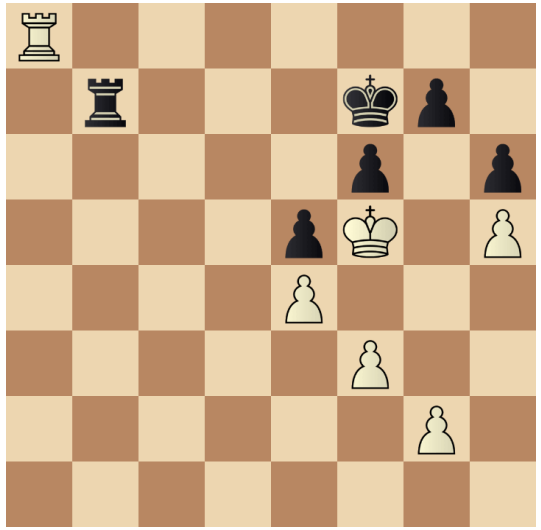

B

21. Kf1 Kf8 22. b3 Rab8
23. Rxe8+ Rxe8

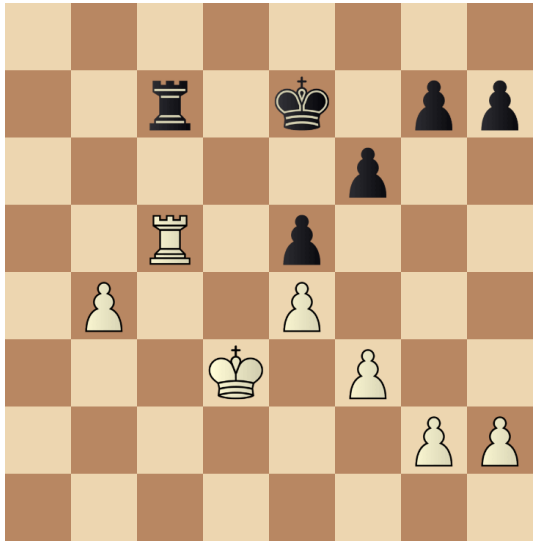

C

25... f6 26. Rae1 Rf7
27. Re8+ Rf8 28. R8e4

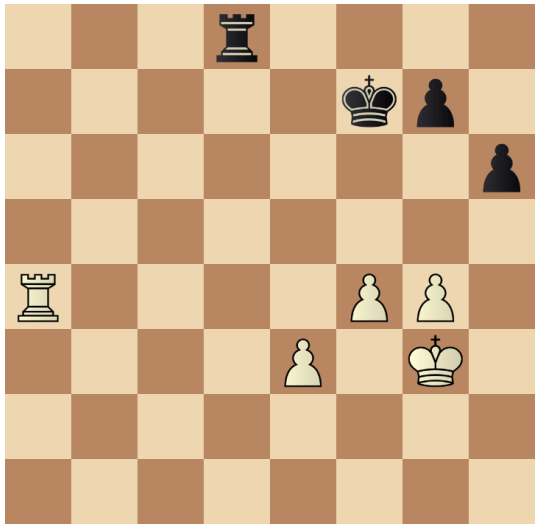

Which position is the most similar to the one in the given example: A, B, or C?

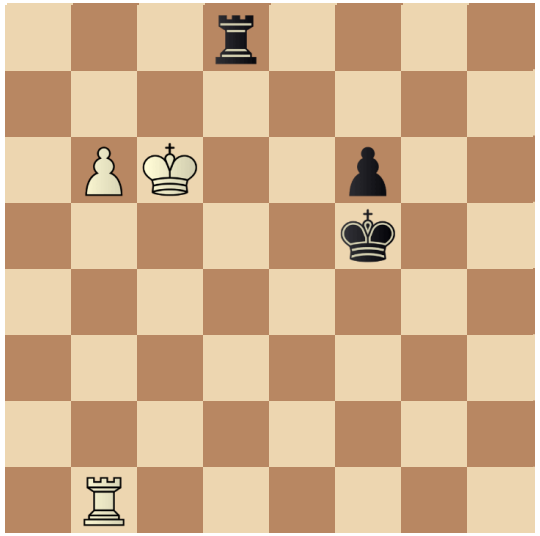

Example 2

1... Rc8+ 2. Kd6 Rd8+ 3. Kc7 Rf8 4. Kd6 Rd8+ 5. Ke7

A

62... Kxf6 63. b7 d2 64. b8=Q d1=Q 65. Qb2+

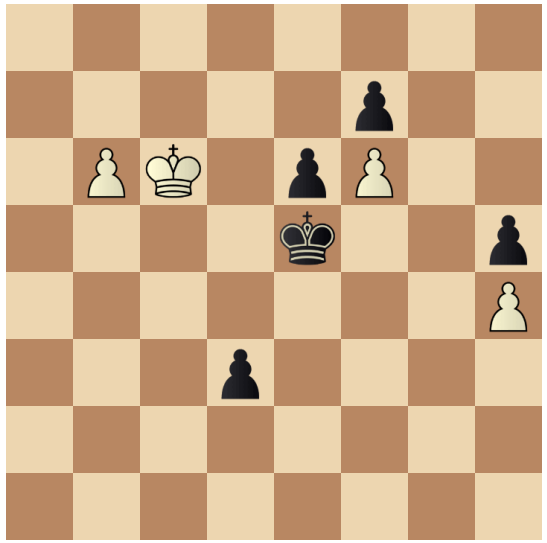

B

69... Ke2 70. Kc7 Kf1 71. Kd8 Kg2 72. Ke7

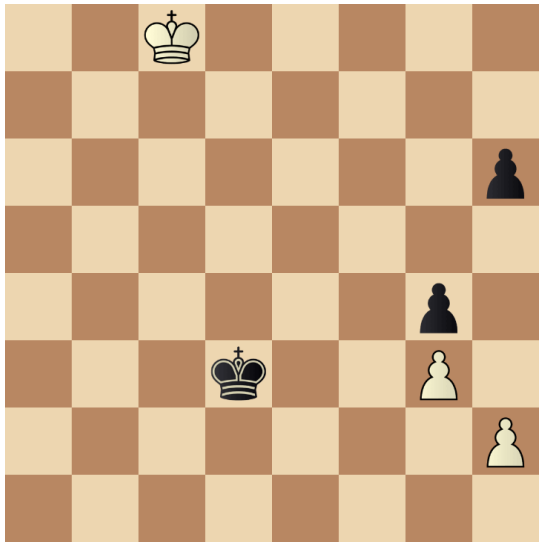

C

48... Rg8 49. Kd6 Rd8+ 50. Kc7 Re8 51. b7

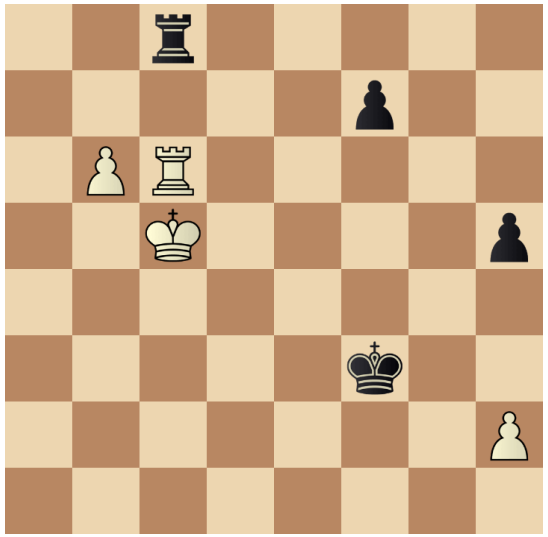

Which position is the most similar to the one in the given example: A, B, or C?

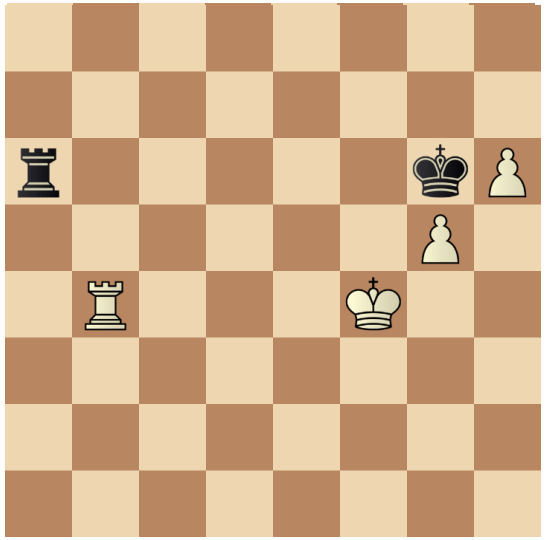

Example 3

1. Rc4 Rb6 2. Ra4 Rc6 3. Re4 Ra6

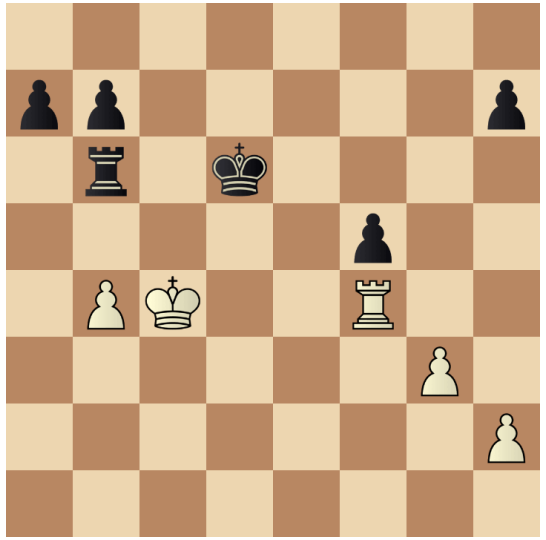

A

44... Rc6+ 45. Kd3 Ke5 46. Rh4 Rb6 47. Kc4

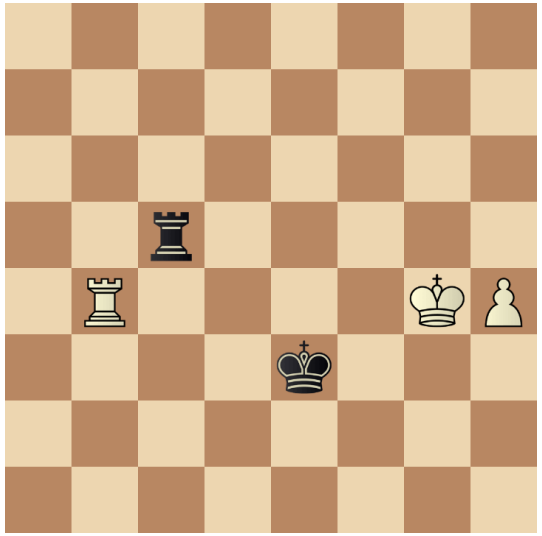

B

47. Ra4 Rc8 48. h5 Rg8+ 49. Kh4 Rh8

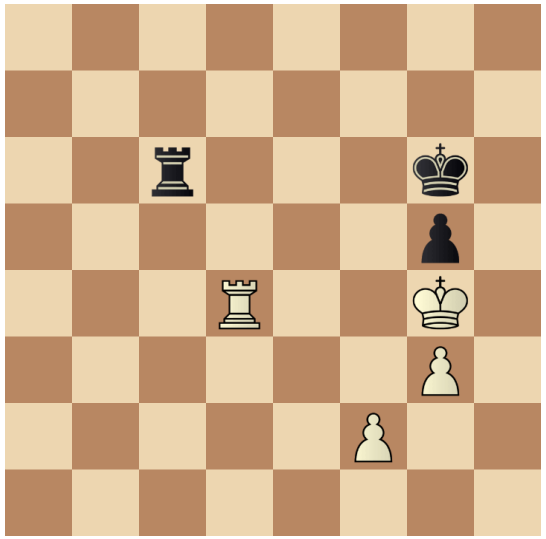

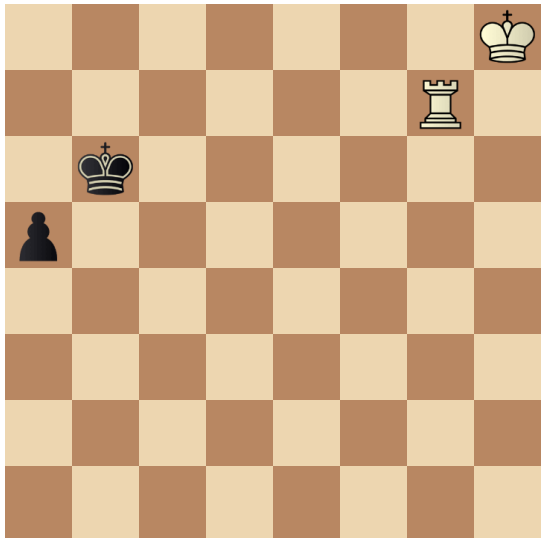

C

54... Rb6 55. Re4 Rc6 56. Re5 Rc4+ 57. Kh3

Which position is the most similar to the one in the given example: A, B, or C?

Example 4

1... Kc5 2. Rg4 Kb5 3. Rg1 Kb4 4. Rb1+ Kc5 5. Kh7

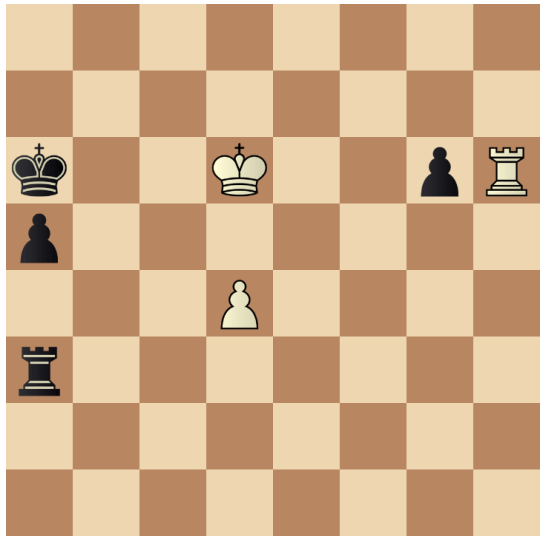

A

52. Rxg6 Kb5 53. Rg5+ Kb4 54. d5 a4

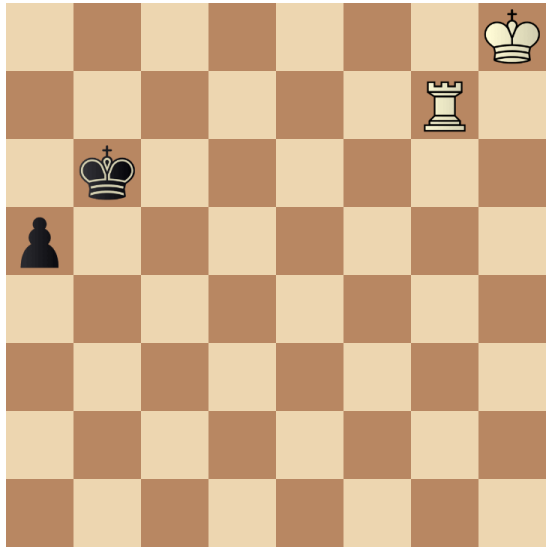

B

1. Kh7 Kb5 2. Kg6 a4 3. Kf5 Kc4

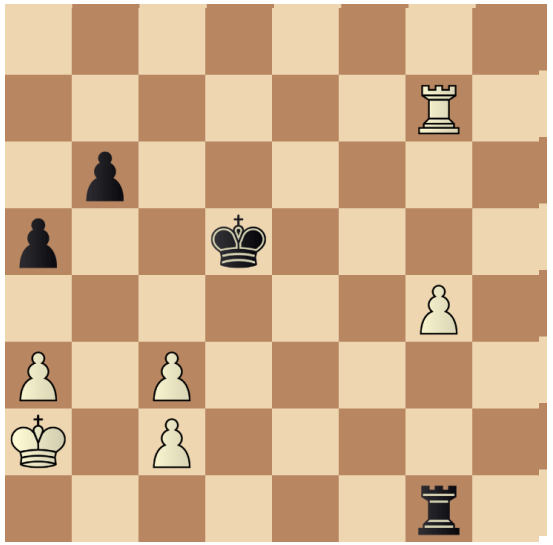

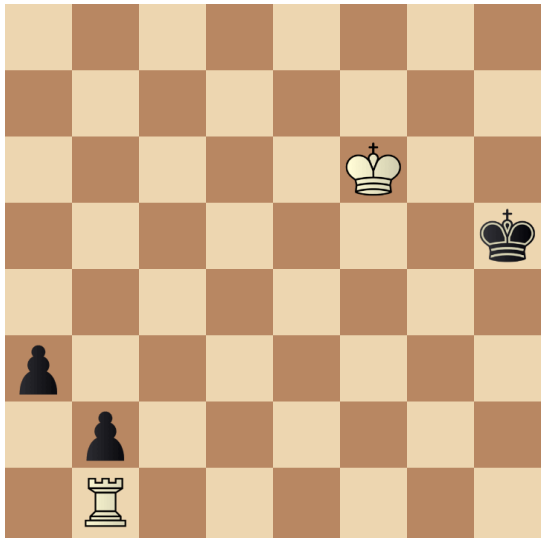

C

46... Rf1 47. a4 Kc6 48. g5 Rc1 49. Kb3

Which position is the most similar to the one in the given example: A, B, or C?

Example 5

1. Ke6 Kg5 2. Kd6 Kg4 3. Kd5 Kh5 4. Kc4 a2

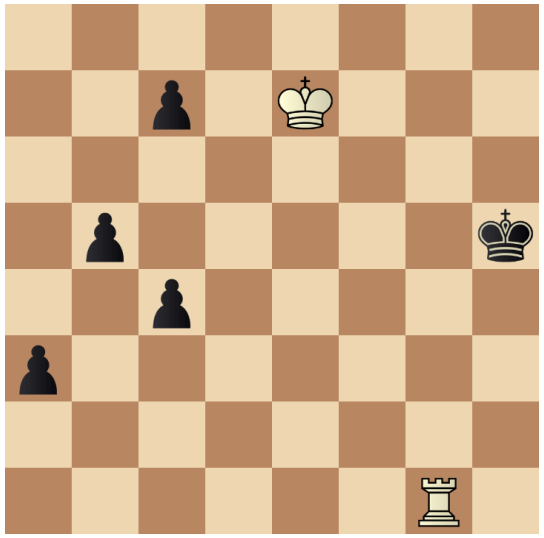

A

70... a2 71. Ke6 b4 72. Kf5 Kh4 73. Kf4

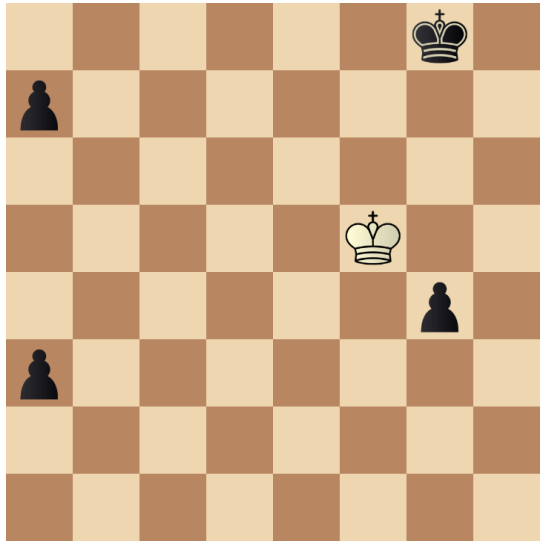

B

49... a5 50. Kxg4 a4 51. Kf3 a2 52. Kf4

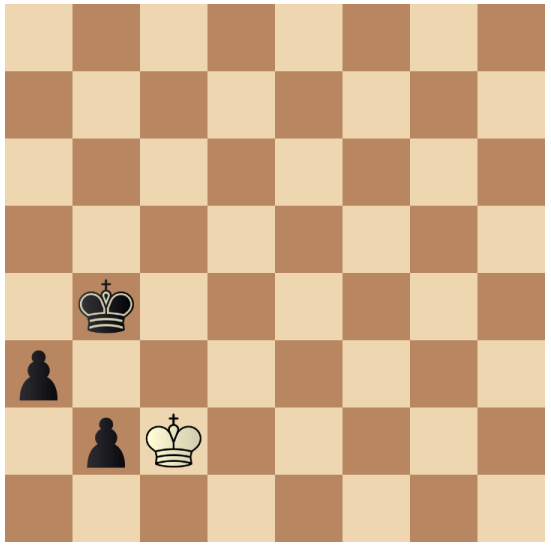

C

78. Kd2 a2 79. Kd3 a1=Q 80. Ke3 b1=Q

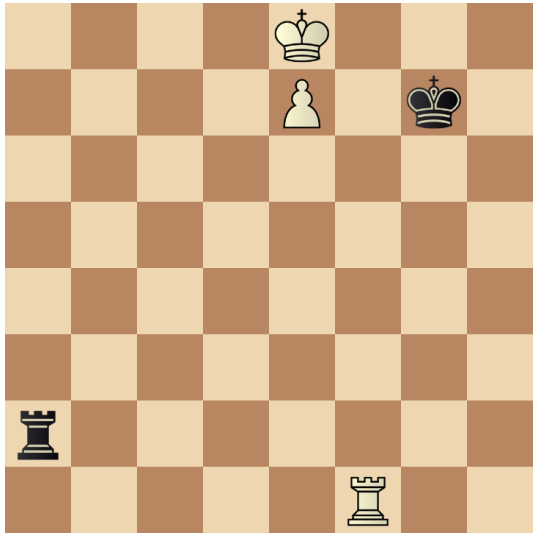

Which position is the most similar to the one in the given example: A, B, or C?

Example 6

1. Rd1 Ra8+ 2. Kd7 Ra7+ 3. Ke6 Ra6+ 4. Rd6 Ra8

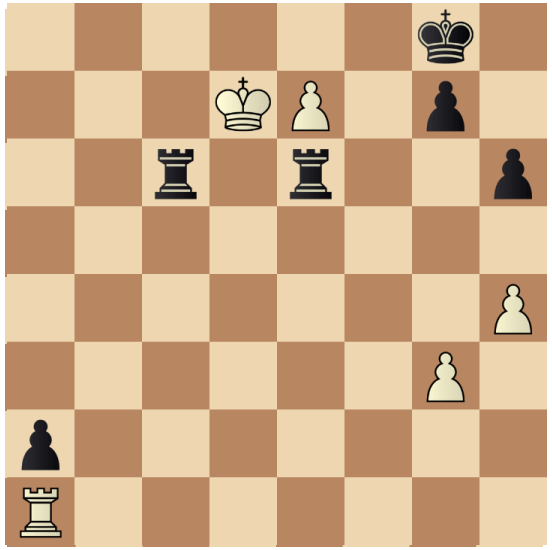

A

55. e8=Q+ Rxe8 56. Kxc6 Ra8 57. Kd6 Ra6+

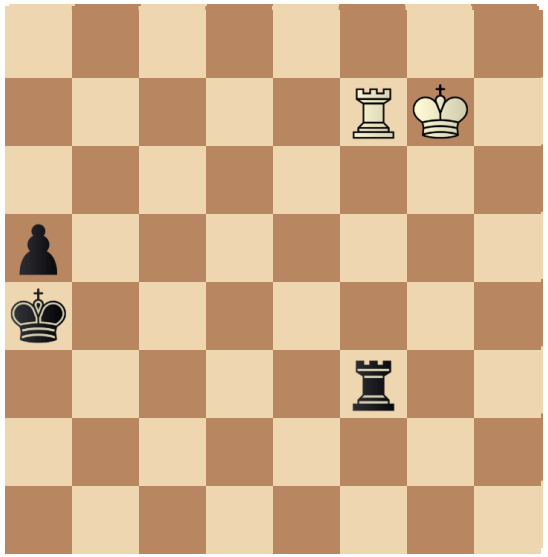

B

74... Rg3+ 75. Kf8 Ka3 76. Ke8 a4 77. Rb7

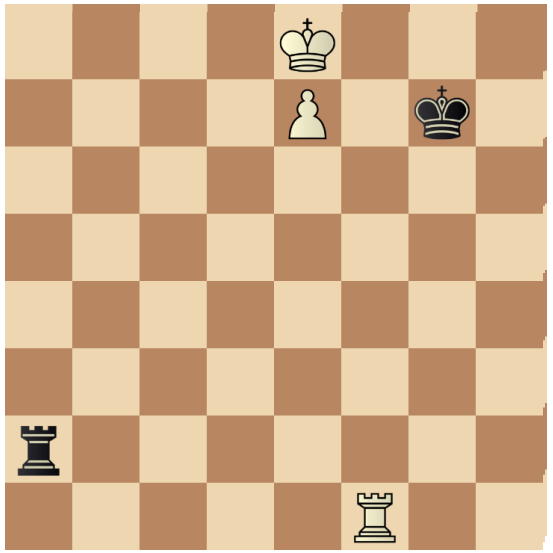

C

1... Ra4 2. Rf7+ Kh6 3. Rf3 Kg5 4. Kf7

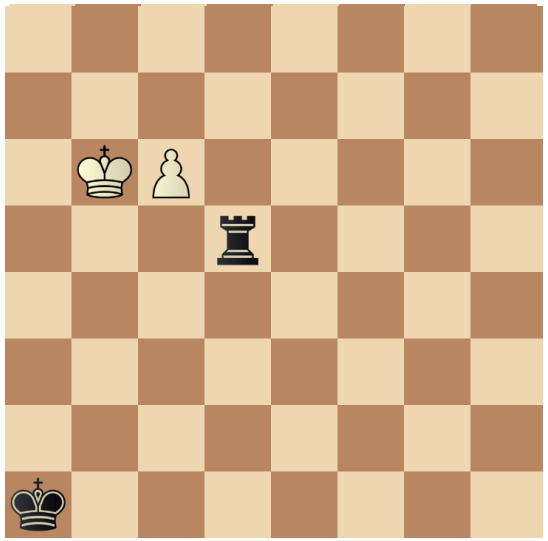

Which position is the most similar to the one in the given example: A, B, or C?

Example 7

1. Ka6 Rc5 2. Kb6 Rc3 3. Kb7 Rxc6
4. Kxc6 Kb1

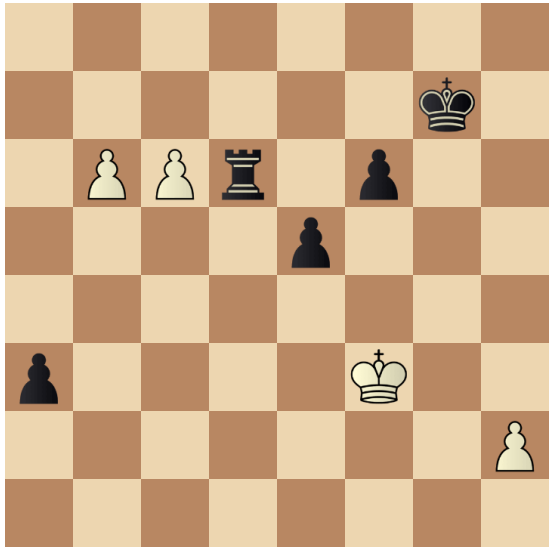

A

55. b7 Rd3+ 56. Ke2 Rb3
57. c7 a2

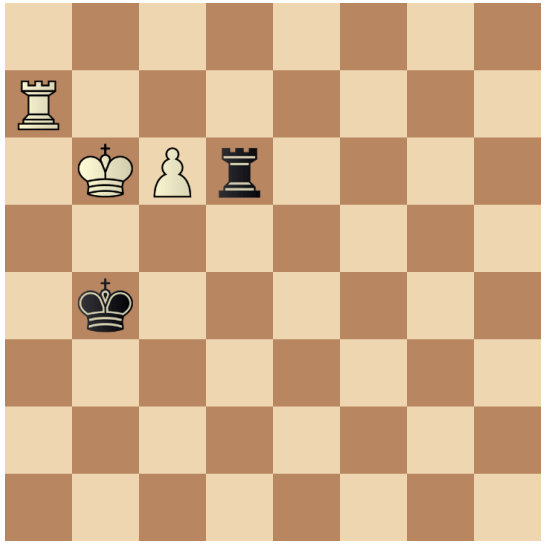

B

64. Rd7 Rxc6+ 65. Kxc6
Kc4 66. Kb6 Kb4

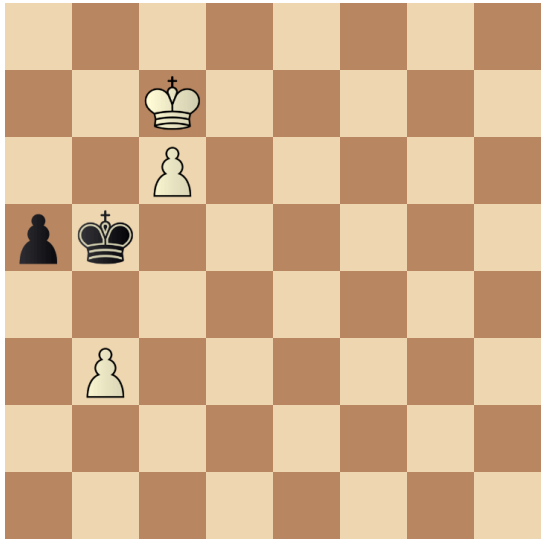

C

62... Kb4 63. Kb6 Kxb3
64. Kxa5 Kc4 65. Ka6

Which position is the most similar to the one in the given example: A, B, or C?

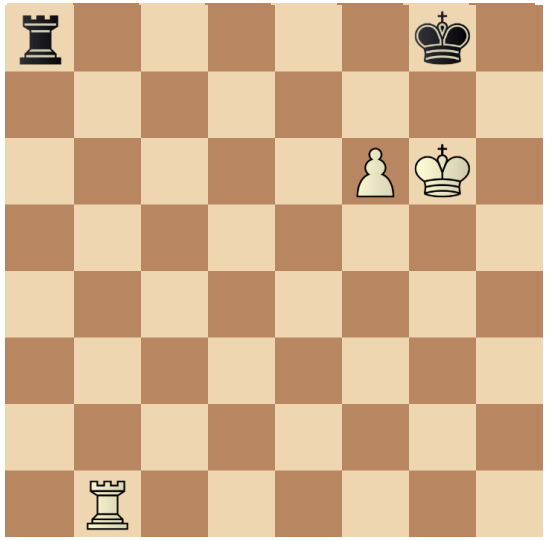

Example 8

1. Rb3 Rc8 2. Rb5 Kf8 3. Rh5 Ke8
4. Rh8+ Kd7

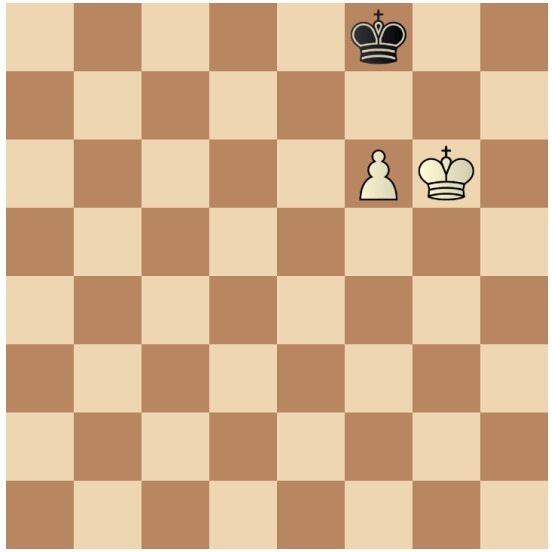

A

58... Ke8 59. Kg7 Kd7 60. Kg6 Ke6 61. Kg7

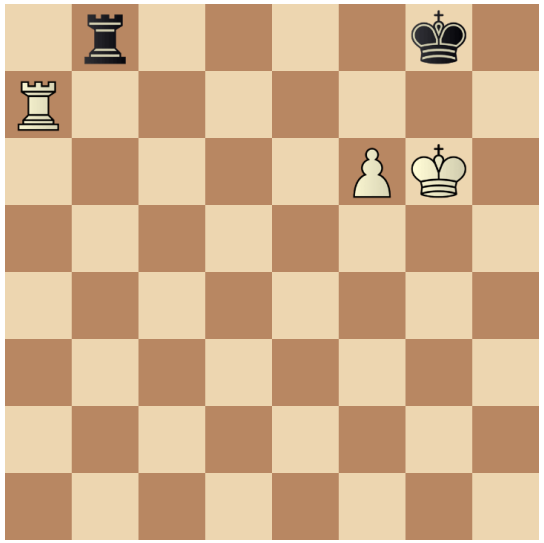

B

1. Rd7 Rc8 2. Rg7+ Kf8
3. Rh7 Ke8

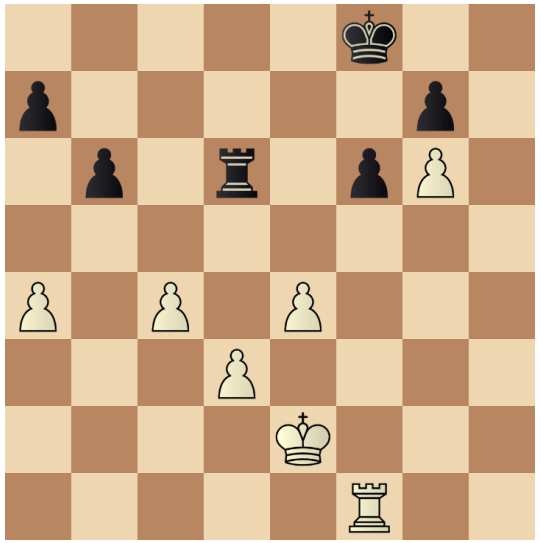

C

38. Rh1 Rd7 39. Rh8+ Ke7 40. Rg8 Ke6

Which position is the most similar to the one in the given example: A, B, or C?

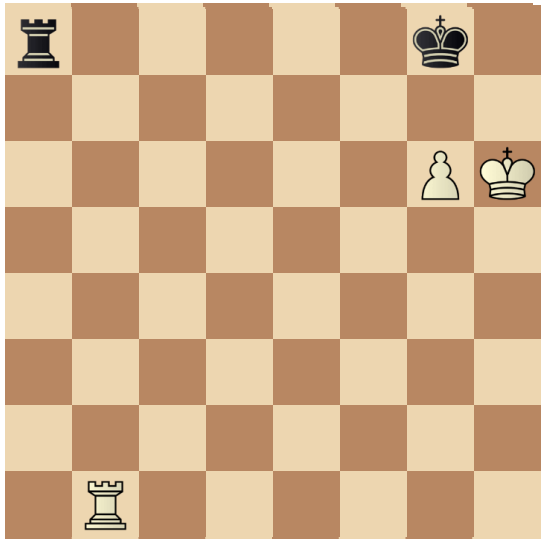

Example 9

1. Rb7 Rd8 2. Rc7 Re8 3. Ra7 Rd8
4. Ra6 Re8

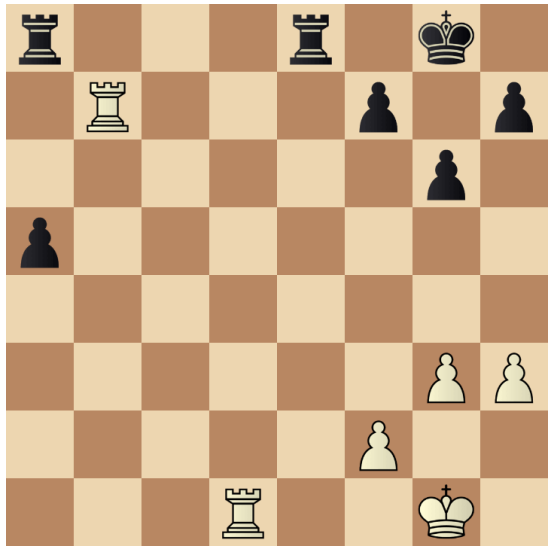

A

39. Kg2 Reb8 40. Re7 Re8
41. Rc7 Red8

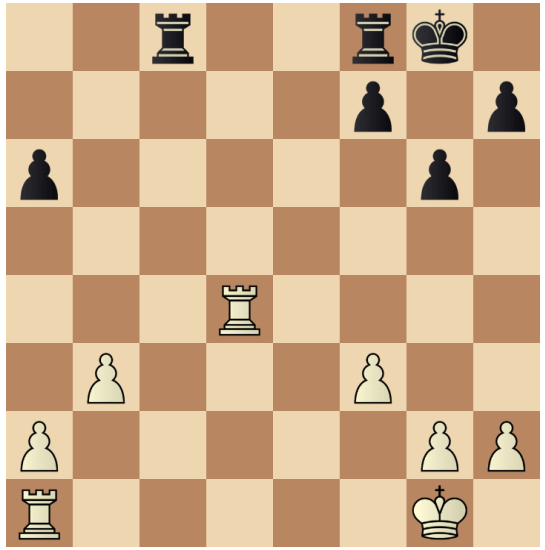

B

24... Rfe8 25. Rd2 Rcd8
26. Rc2 Rc8 27. Rd2

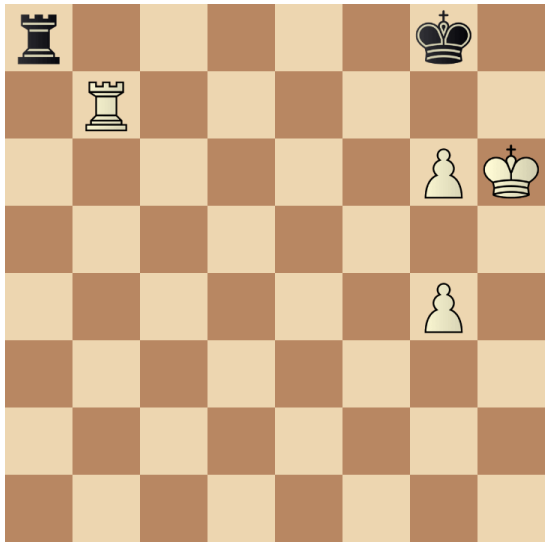

C

1. Rb6 Re8 2. g5 Ra8 3. Rc6 Re8

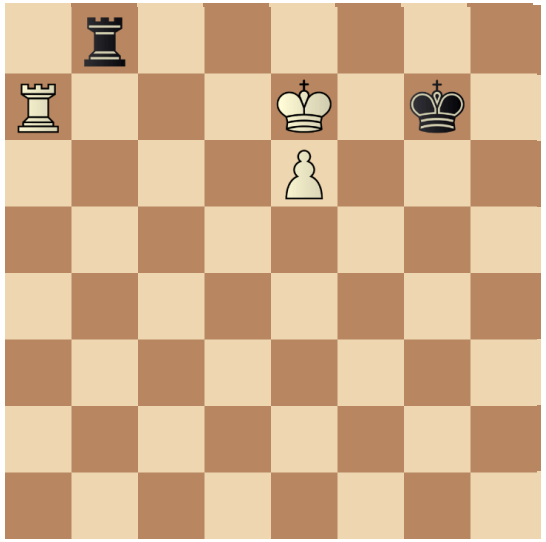

Which position is the most similar to the one in the given example: A, B, or C?

Example 10

1. Rd7 Ra8 2. Rd6 Kg6 3. Rd1 Ra7+
4. Rd7 Ra2

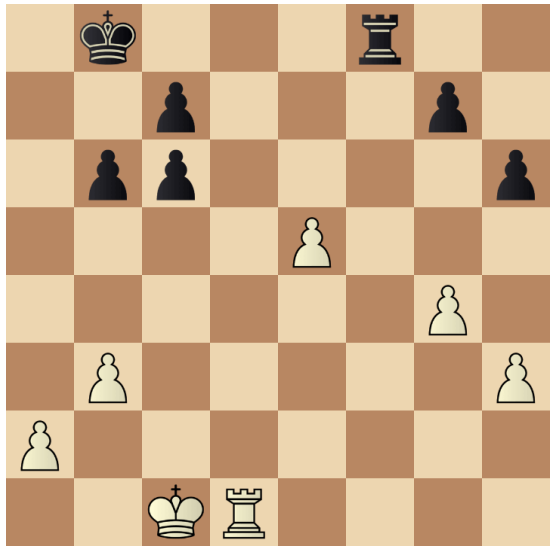

A

32... Re8 33. Rd7 Rxe5 34. Rxg7 Re1+ 35. Kb2

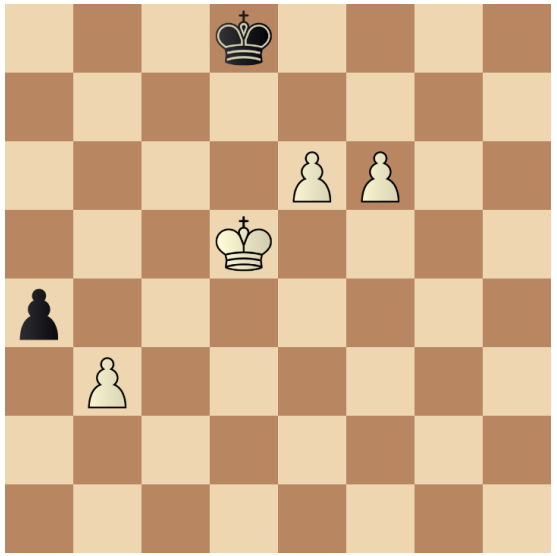

B

51... a3 52. Kd6 Ke8 53. e7 Kf7 54. Kc7

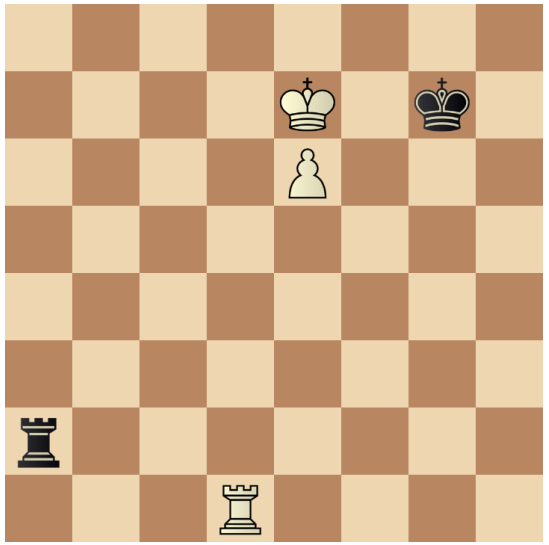

C

1... Rg2 2. Kd7 Ra2 3. e7 Re2 4. Rg1+

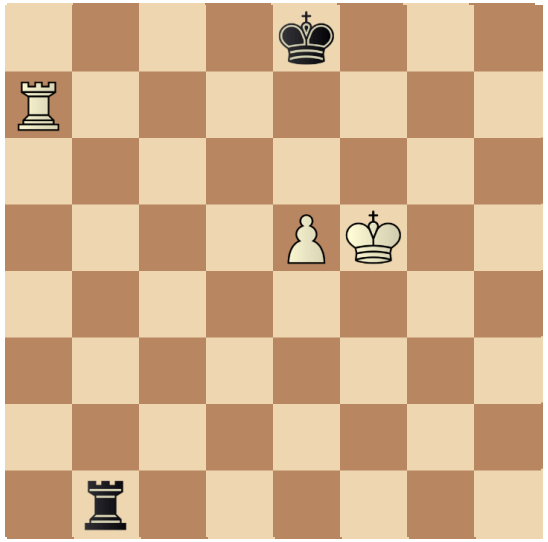

Which position is the most similar to the one in the given example: A, B, or C?

Example 11

1. Ra8+ Kd7 2. Ra7+ Ke8 3. Kf6 Re1 4. Ke6 Kf8

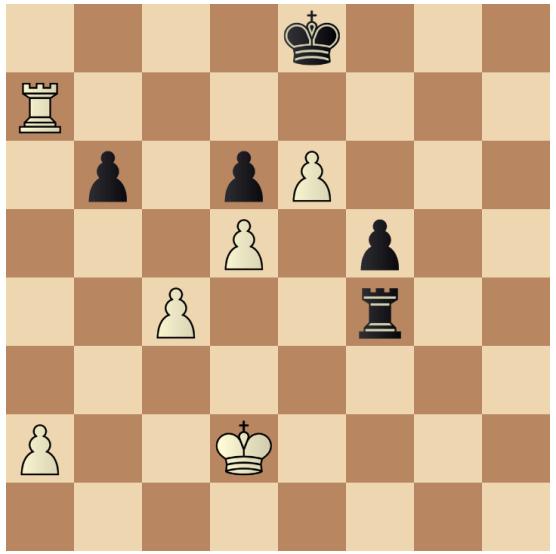

A

52... Rg4 53. Ra8+ Ke7 54. Ra7+ Ke8 55. Kc3

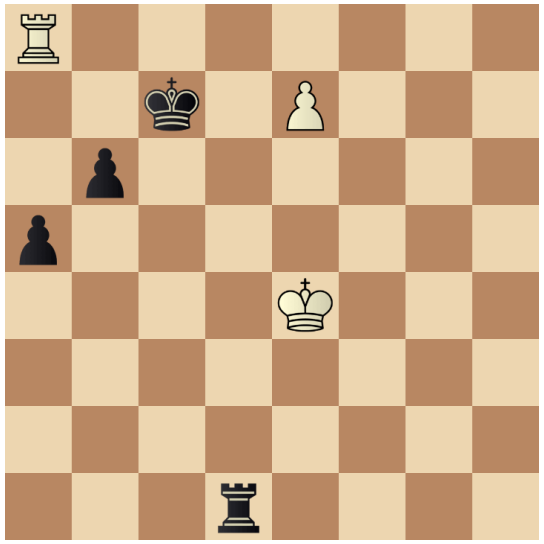

B

46... Kd6 47. Rd8+ Kxe7 48. Rxd1 b5 49. Kd5

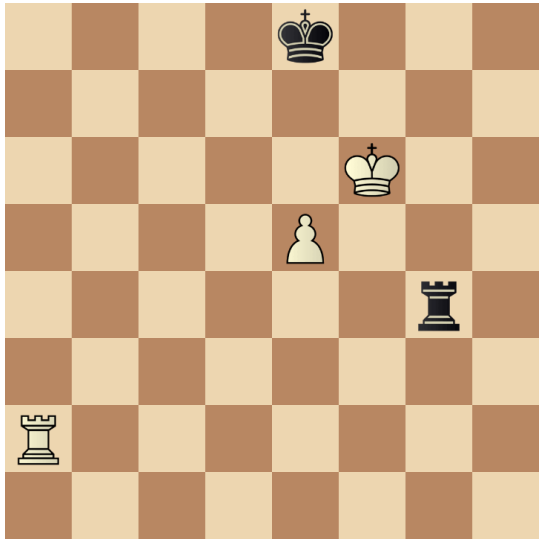

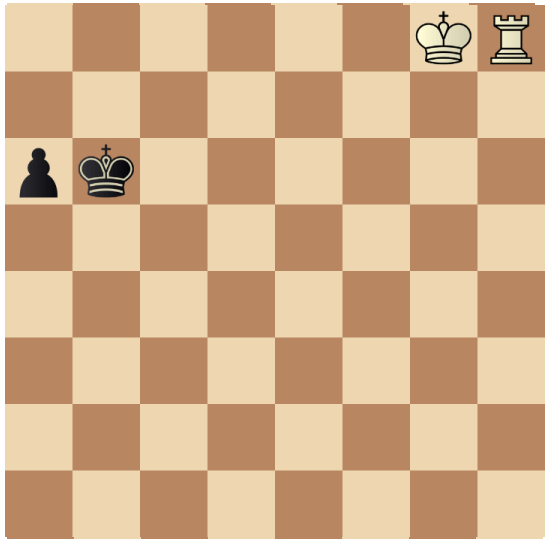

C

54... Rf4+ 55. Ke6 Kf8 56. Ra8+ Kg7 57. Kd7

Which position is the most similar to the one in the given example: A, B, or C?

Example 12

1... Kb5 2. Kf7 Kc4 3. Ra8 Kb4 4. Rxa6 Kb3 5. Rc6

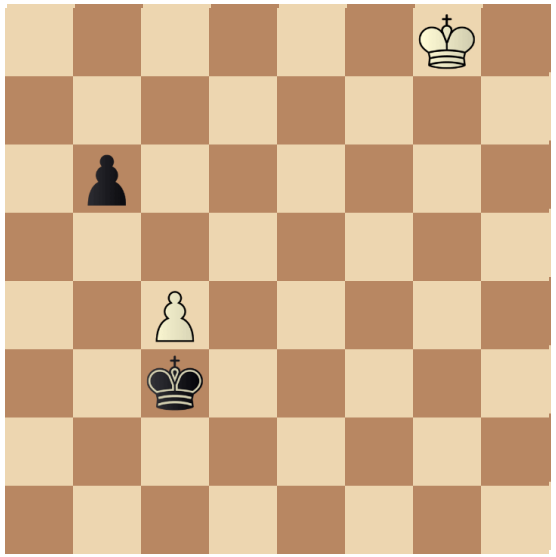

A

62... Kd4 63. Kg7 Kxc4 64. Kf7 Kd4 65. Kg6

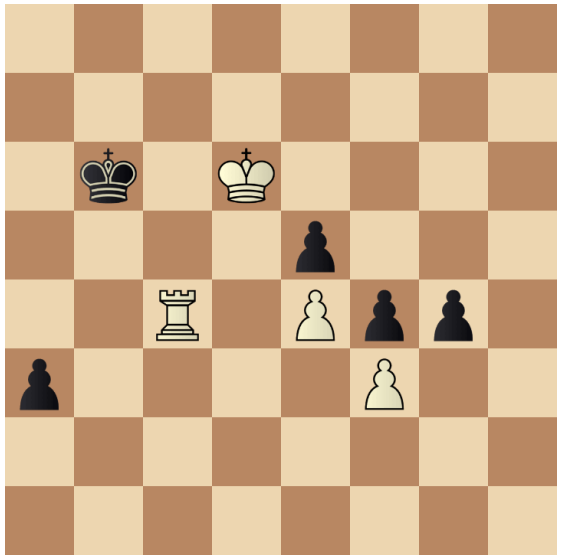

B

52... g3 53. Kxe5 Kb5 54. Rc3 g2 55. Rb3+

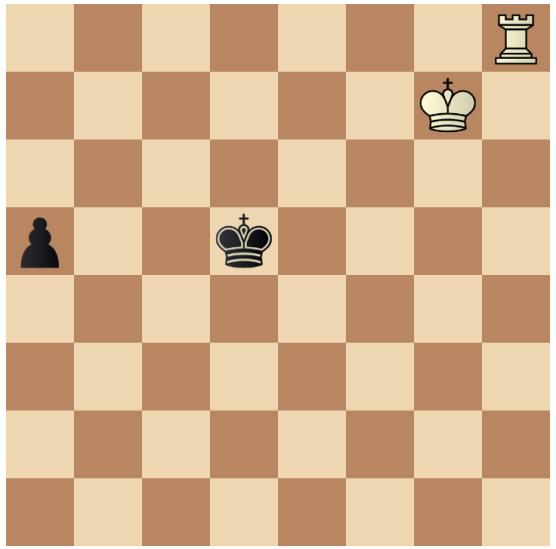

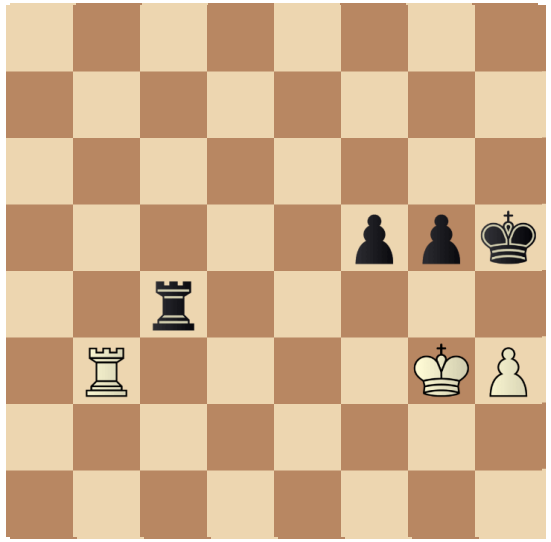

C

68... Kc5 69. Kf6 a4 70. Kf5 a3 71. Ra8

Which position is the most similar to the one in the given example: A, B, or C?

Example 13

1. Rb7 f4+ 2. Kg2 Rc2+ 3. Kf3 Rh2
4. Rh7+ Kg6

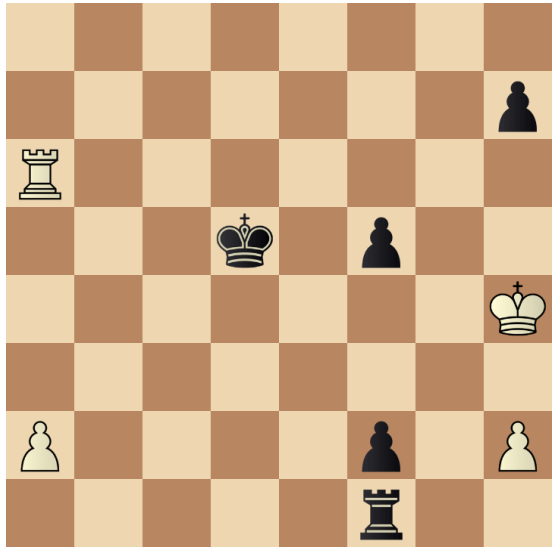

A

45. Ra5+ Ke4 46. Kg3 f4+
47. Kg2 Rh1

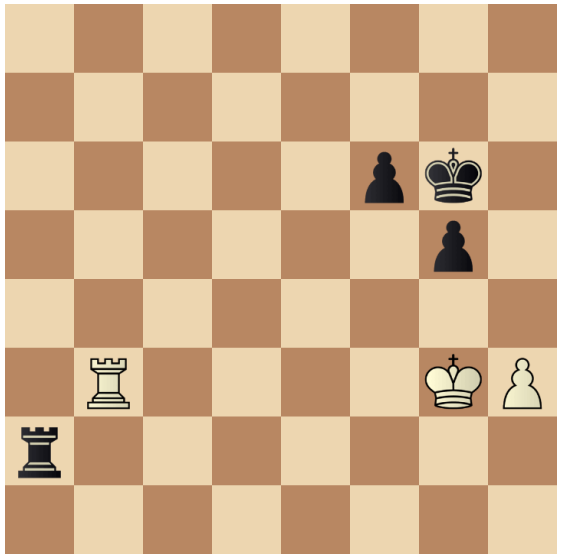

B

71... Ra4 72. Rb6 Kf7 73.
Rb5 Ra8 74. Kh2

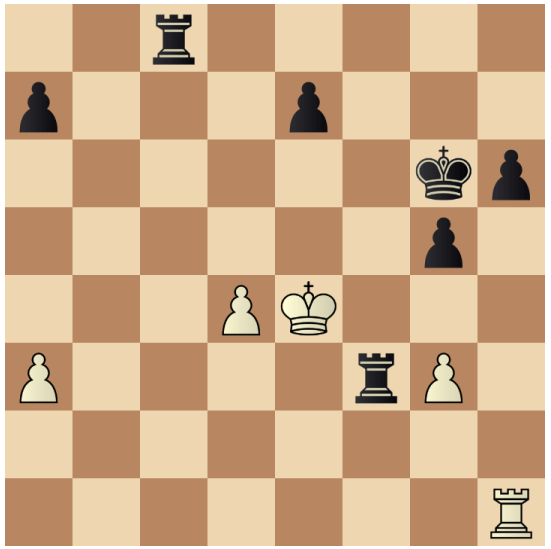

C

45. g4 Rcc3 46. Kd5
Rf4 47. Rg1 Kf6

Which position is the most similar to the one in the given example: A, B, or C?

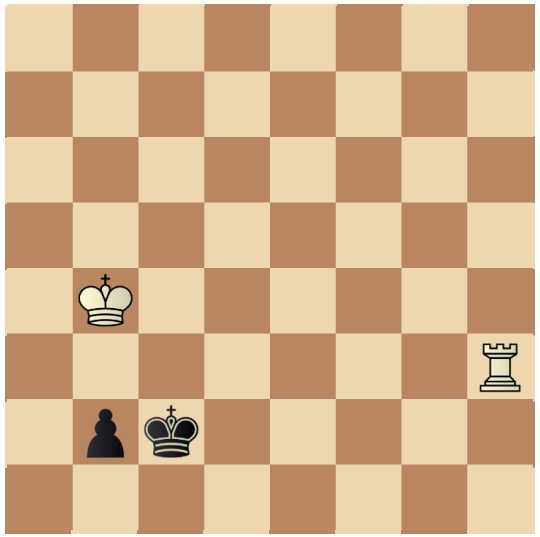

Example 14

1. Kc4 b1=Q 2. Rh2+ Kc1 3. Rh1+ Kb2 4. Rxb1+ Kxb1

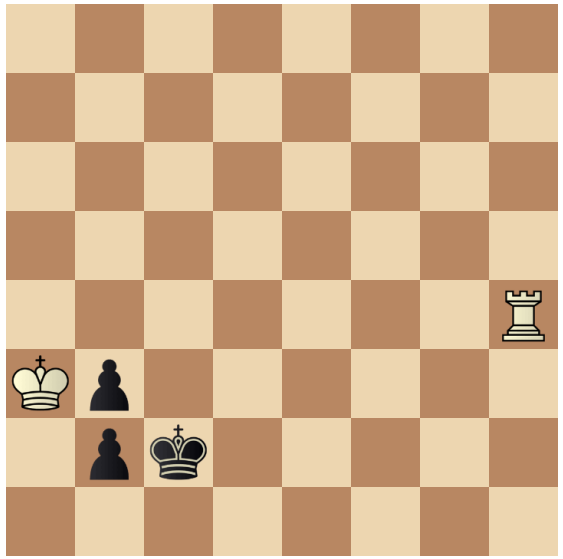

A

71. Rh1 b1=R 72. Rxb1 Kxb1 73. Kxb3 Kc1

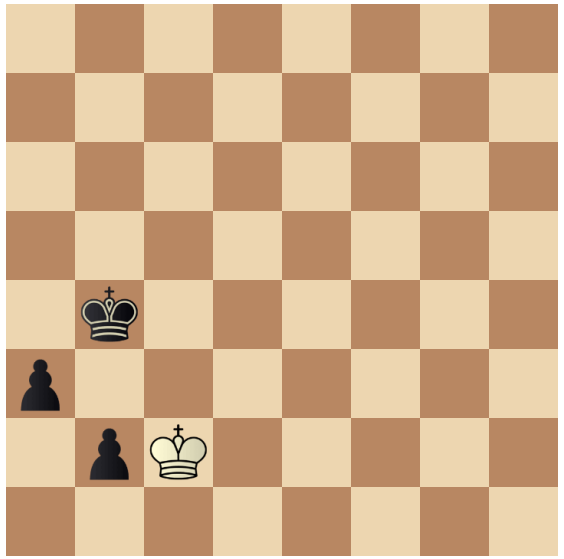

B

78. Kd2 a2 79. Kd3 a1=Q 80. Ke3 b1=Q

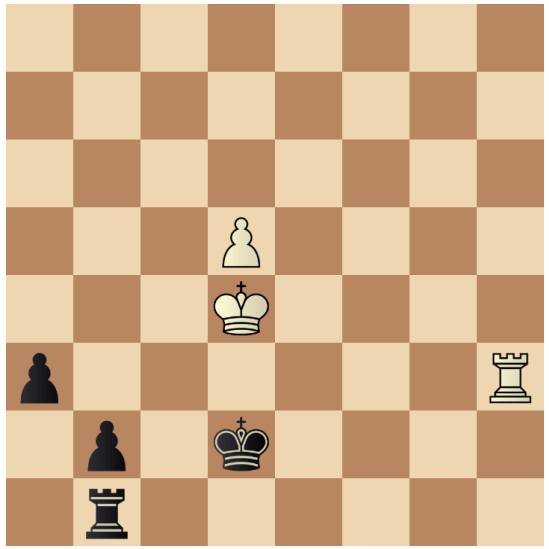

C

80. d6 Rd1 81. Rd3+ Ke2 82. Rxd1 a2

Which position is the most similar to the one in the given example: A, B, or C?

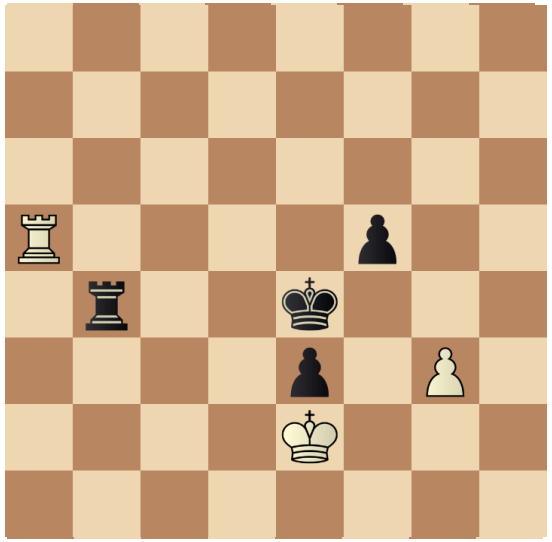

Example 15

1... Rb2+ 2. Ke1 Rd2 3. Ra4+ Rd4
4. Ra8 Kf3 5. Ra5

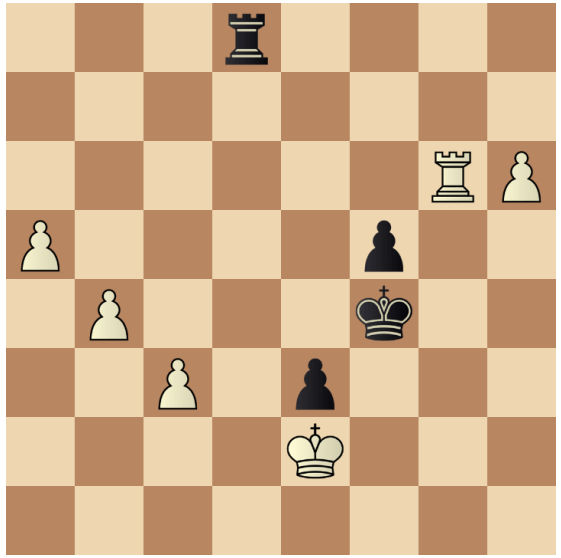

A

46... Rd5 47. Ke1 Rd2 48. a6 Kf3 49. h7

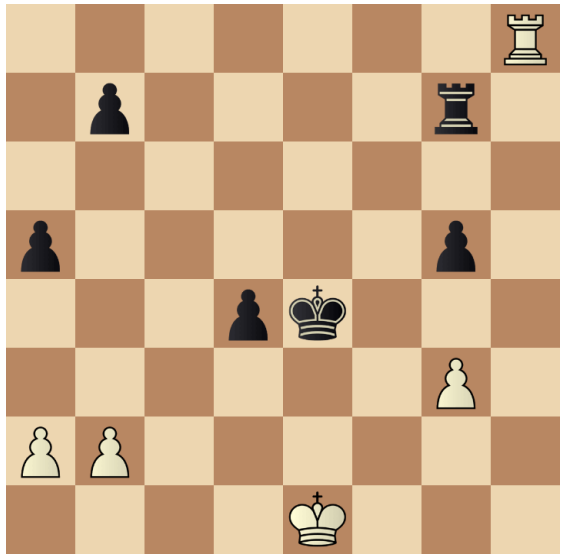

B

38. g4 Kf3 39. Rd8 Re7+ 40. Kd1 Kxg4

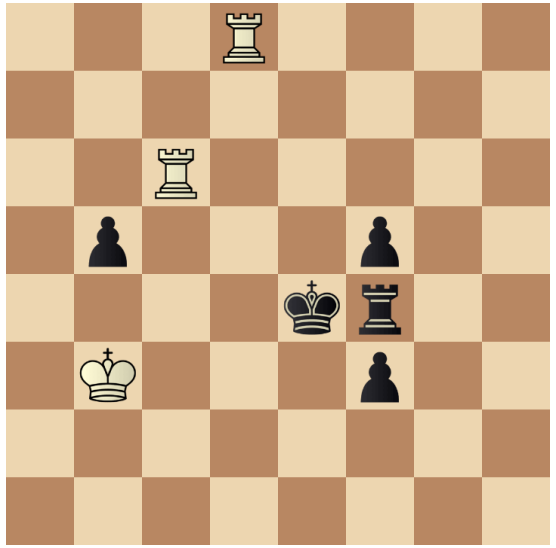

C

73... Ke3 74. Rc3+ Kf2 75. Kc2 Kg2 76. Rdd3